Helping With Math

Division of Numbers within 100

GRADE 3

Division is one of the four basic mathematics operations. It is the process of breaking a number into equal number of parts or groups. This worksheet pack will guide you to divide numbers.

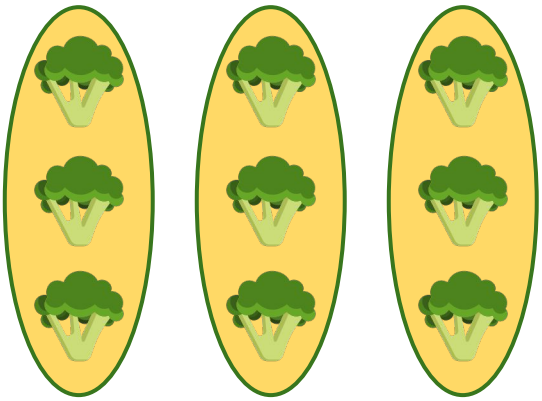

$$9 \div 3 = 3$$

What is Division?

- **It is the opposite of multiplication.**
- **It is the result of 'fair sharing'.**
- **The method of distributing a group of things, objects, or numbers into equal parts.**

CONCEPTS OF DIVISION

❖ **The main goal of division is to see how many equal groups are sharing fairly.**

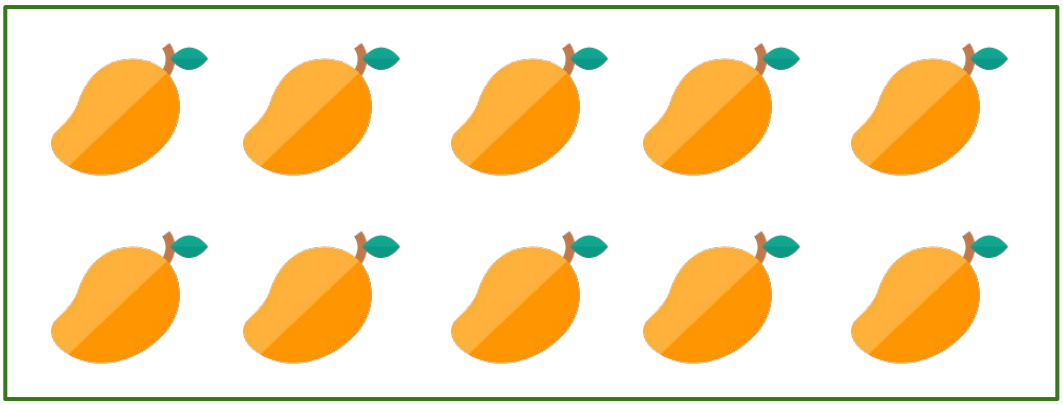

Is it possible to group these 10 mangoes into 2's?

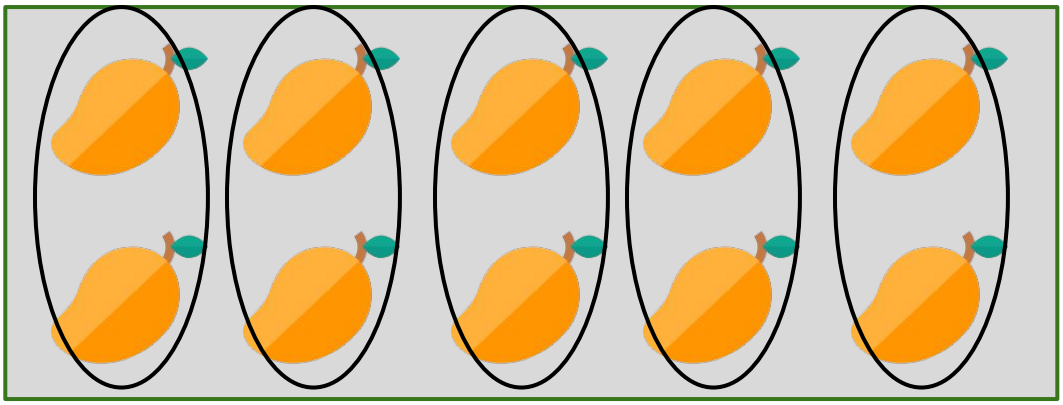

It is possible to group 10 into 2's!
We actually made 5 equal groups.

DIVISION SENTENCE

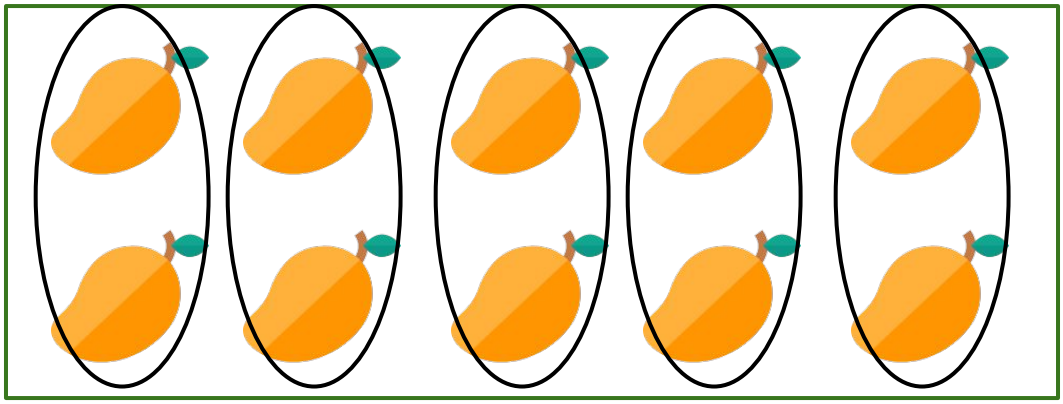

We can represent the picture above using mathematical symbols. A division sentence looks like this...

$$10 \div 2 = 5$$

Dividend	Divisor	Quotient
The number you are dividing up	The number you are dividing by	The answer or result

DIVISION SENTENCE

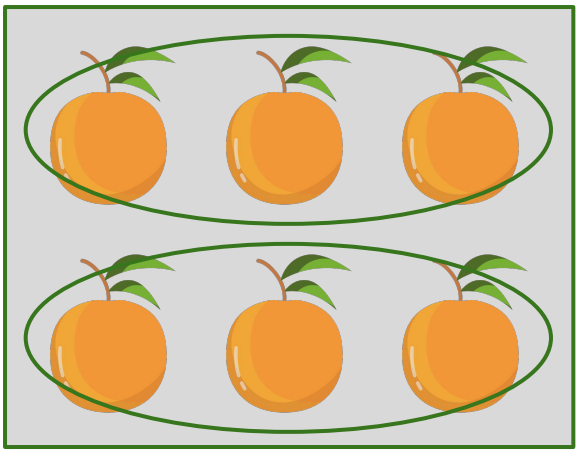

Write the division sentence here:

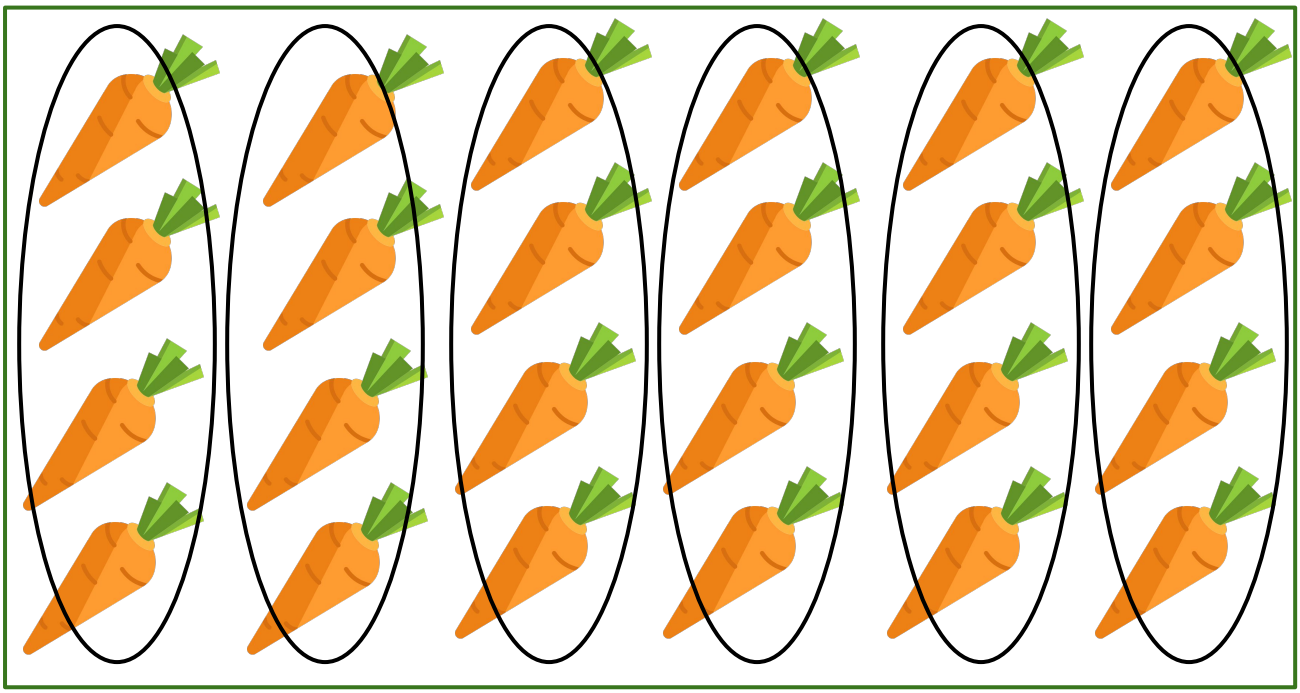

Write the division sentence here:

Dividend:

Divisor:

Quotient:

EXAMPLES OF DIVISION OF NUMBERS

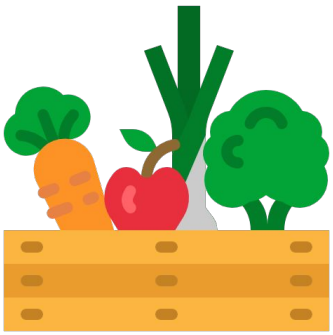

$$12 \div 4 =$$

DRAW ANY KIND OF FRUIT TO REPRESENT THE DIVISION SENTENCE

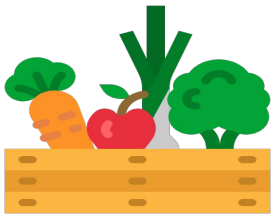

$$30 \div 5 =$$

DRAW ANY KIND OF VEGETABLE TO REPRESENT THE DIVISION SENTENCE

TABLE OF ACTIVITIES

1. Helping Mr. Fruity
2. Fruity Groupy
3. Veggie Sentence
4. Fruits for Sale
5. Fruit Servings
6. The Fruit Stand
7. Vegetables for Sale
8. Mixed Fruits and Veggies
9. Making Fair Share
10. Solving with Apples

HELPING MR. FRUITY

These baskets can only be filled when the fruits are equally grouped together. Help Mr. Fruity to finish the task.

1

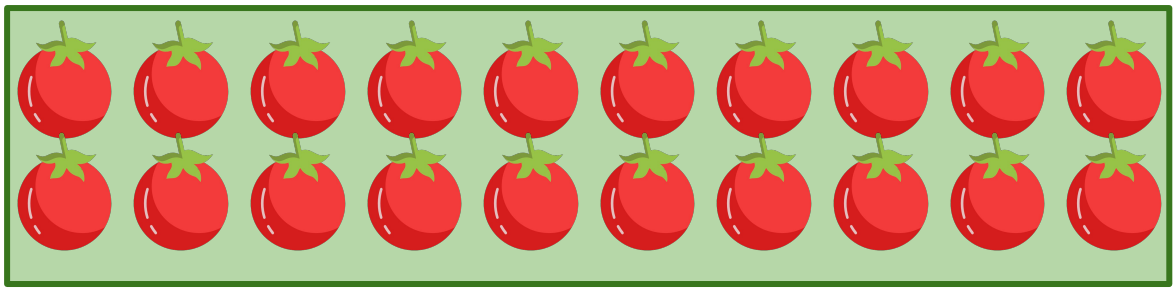

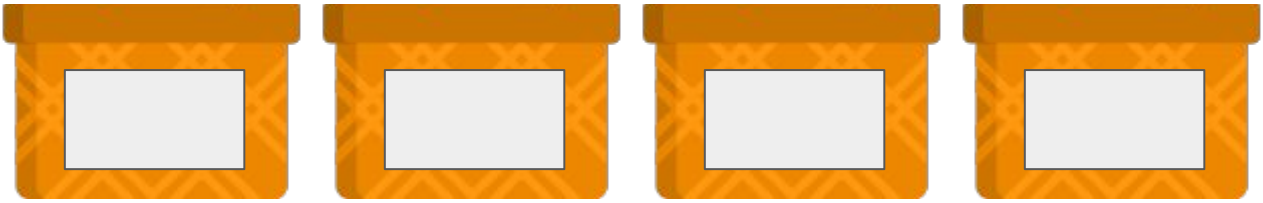

2

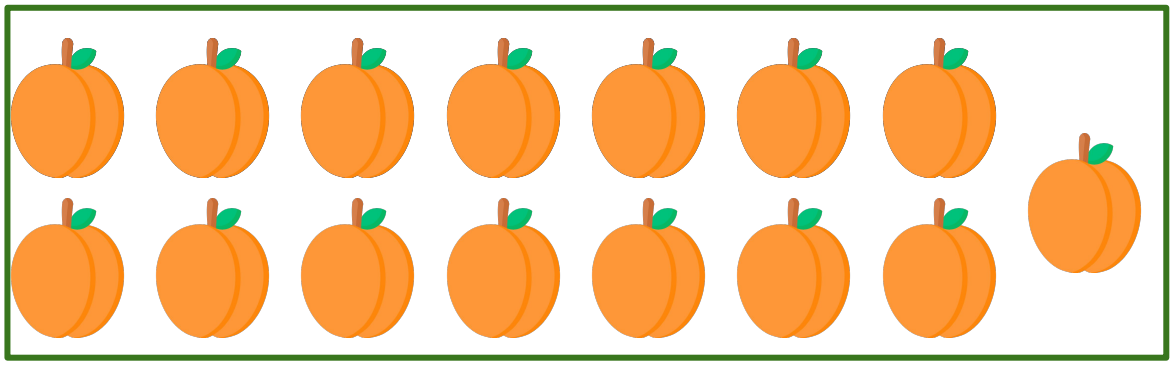

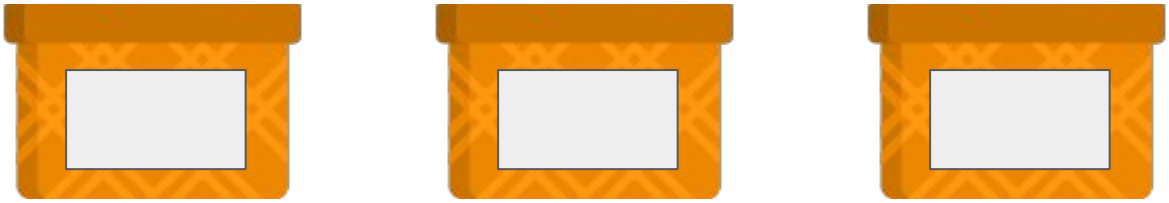

FRUITY GROUPY

Perform division to find the answer. Encircle the correct group of fruits that corresponds the quotient.

1

$6 \div 3 =$ ____

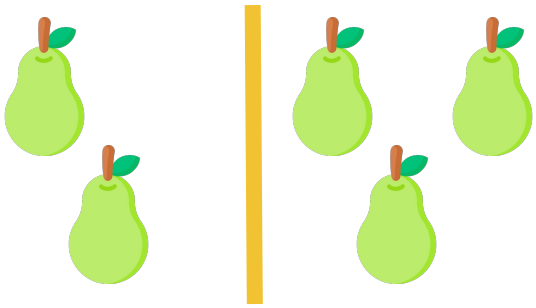

2

$15 \div 5 =$ ____

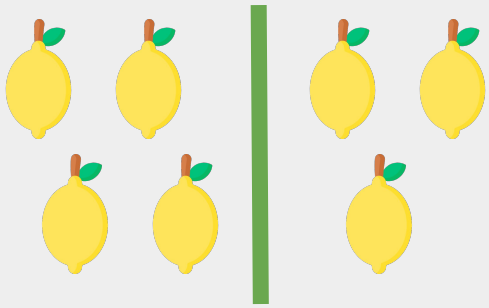

3

$16 \div 4 =$ ____

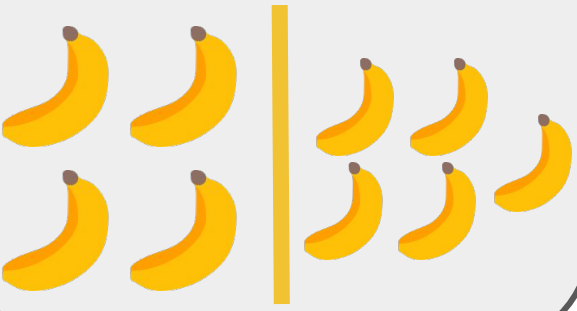

4

$22 \div 11 =$ ____

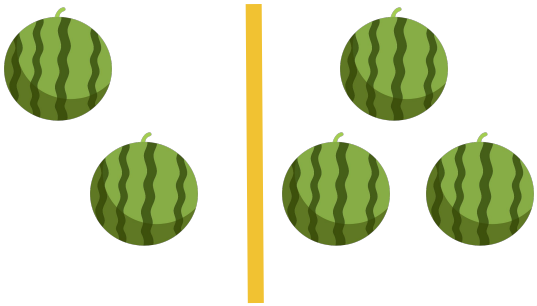

VEGGIE SENTENCE

Write a division sentence for the following group of vegetables.

1

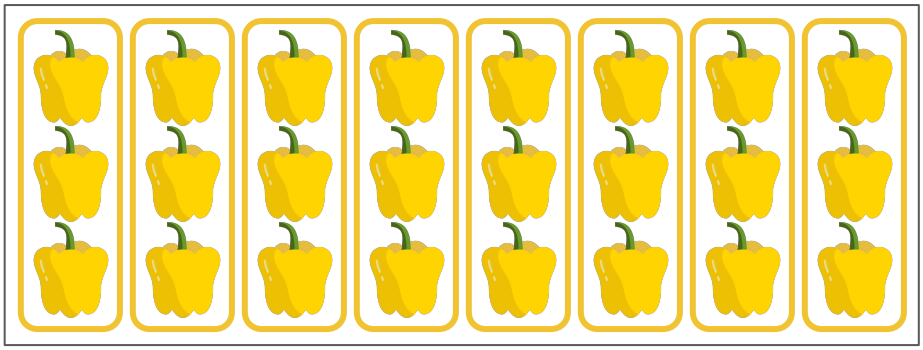

DIVISION SENTENCE

2

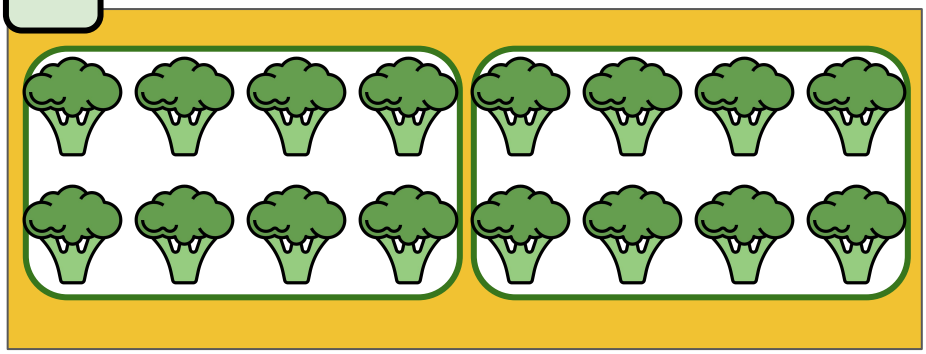

DIVISION SENTENCE

3

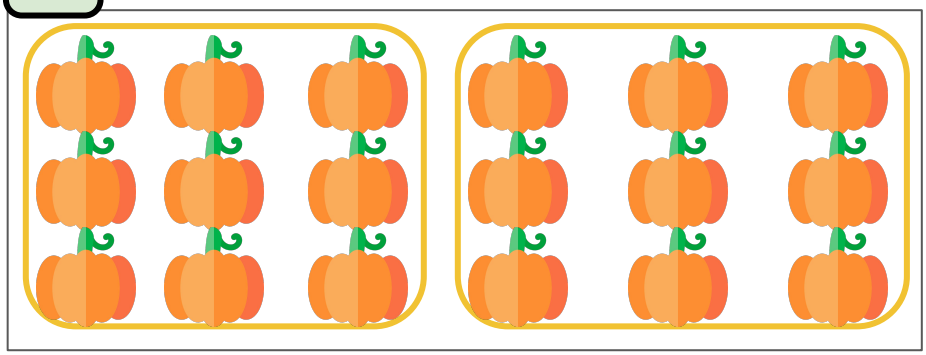

DIVISION SENTENCE

FRUITS FOR SALE

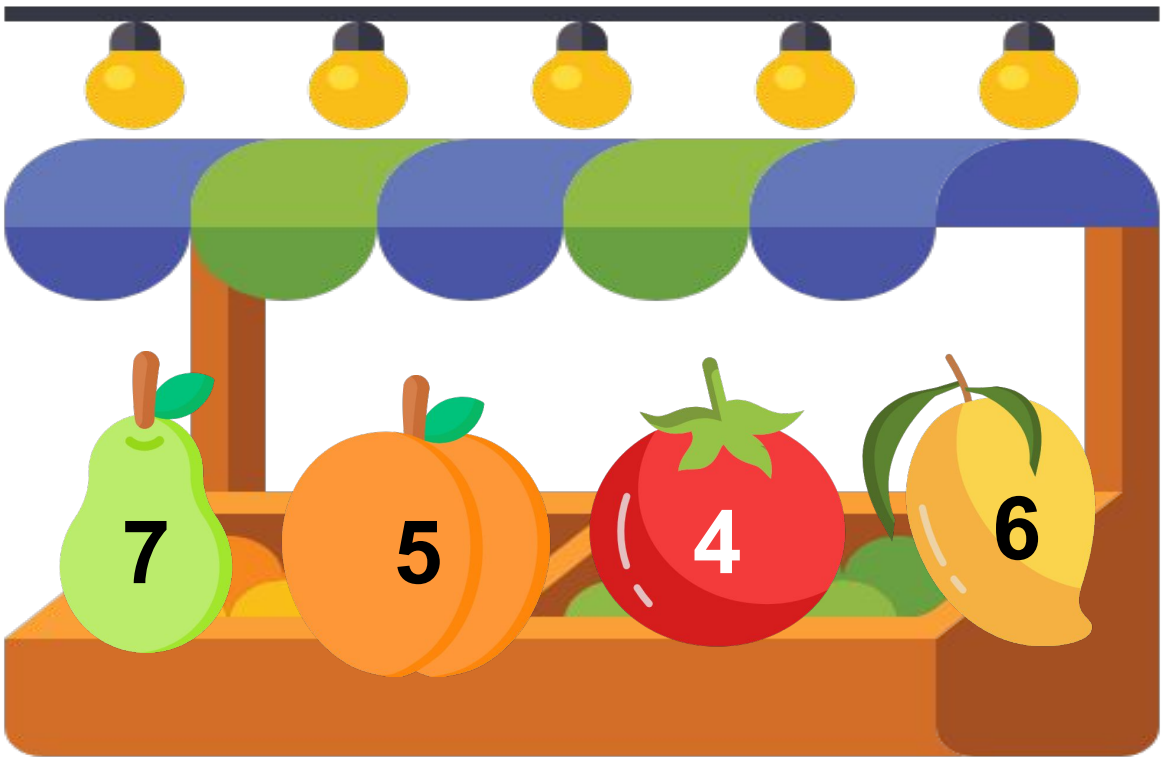

Write the name of the fruit that contains the correct quotient.

1. $40 \div 10$ =

2. $24 \div 4$ =

3. $30 \div 6$ =

4. $63 \div 9$ =

FRUIT SERVINGS

Group the set of fruits given the desired number.

Group the slices of watermelon into 4's.

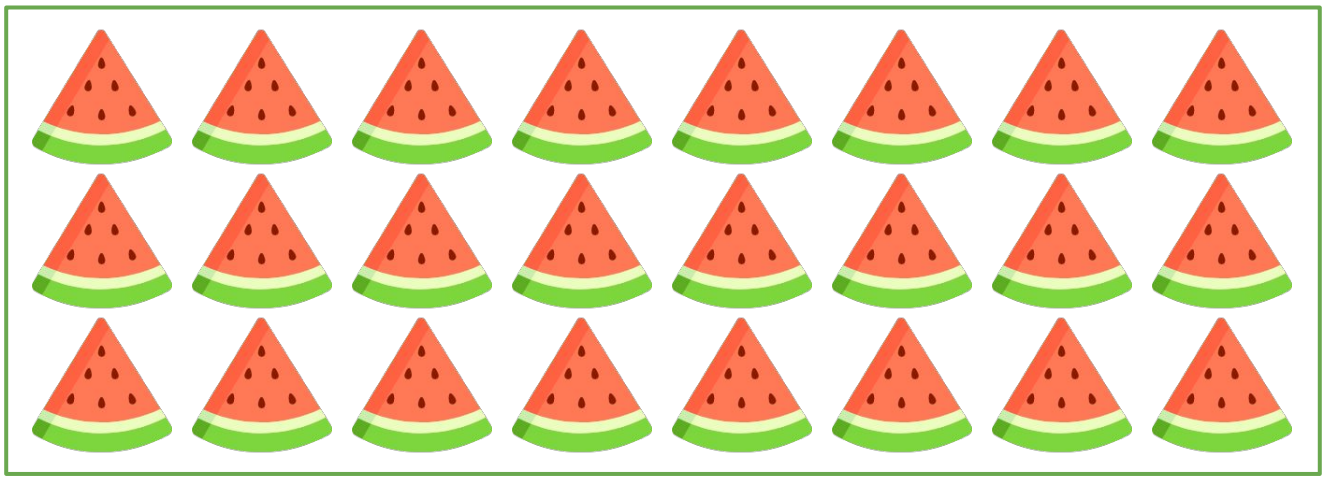

Group these pineapples into 7's.

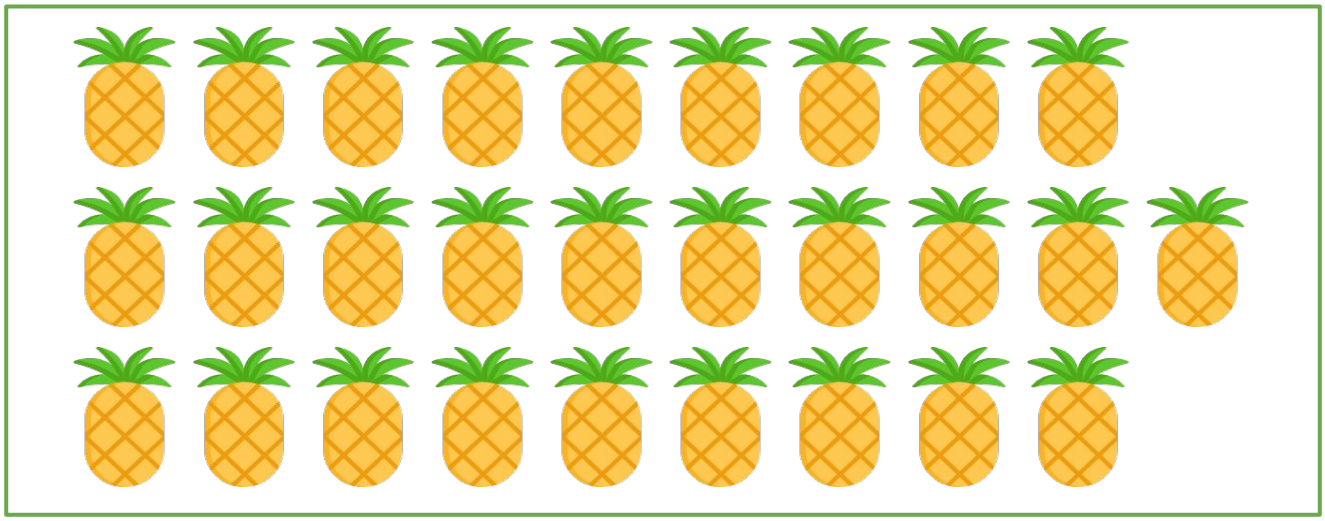

THE FRUIT STAND

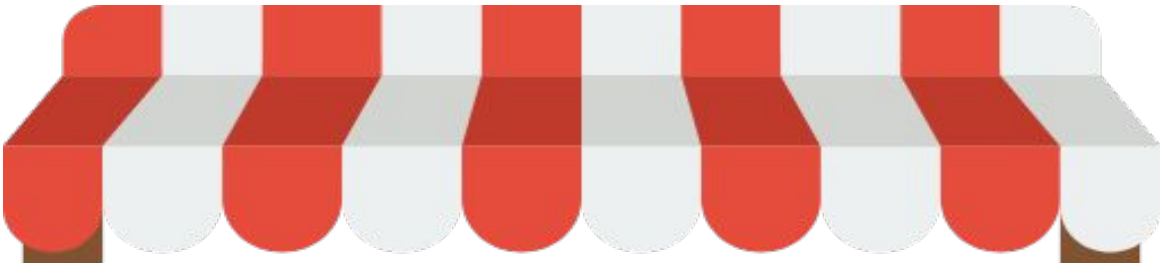

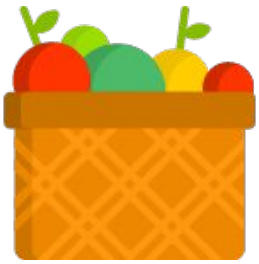

Let us find some division concepts! Encircle the words that are related to division.

F	D	D	T	A	O
I	I	I	N	P	A
F	V	V	E	S	P
J	I	I	I	D	O
Q	S	D	T	I	L
E	O	E	O	V	U
C	R	N	U	I	L
Y	S	D	Q	D	O
O	Y	B	S	E	E

VEGETABLES FOR SALE

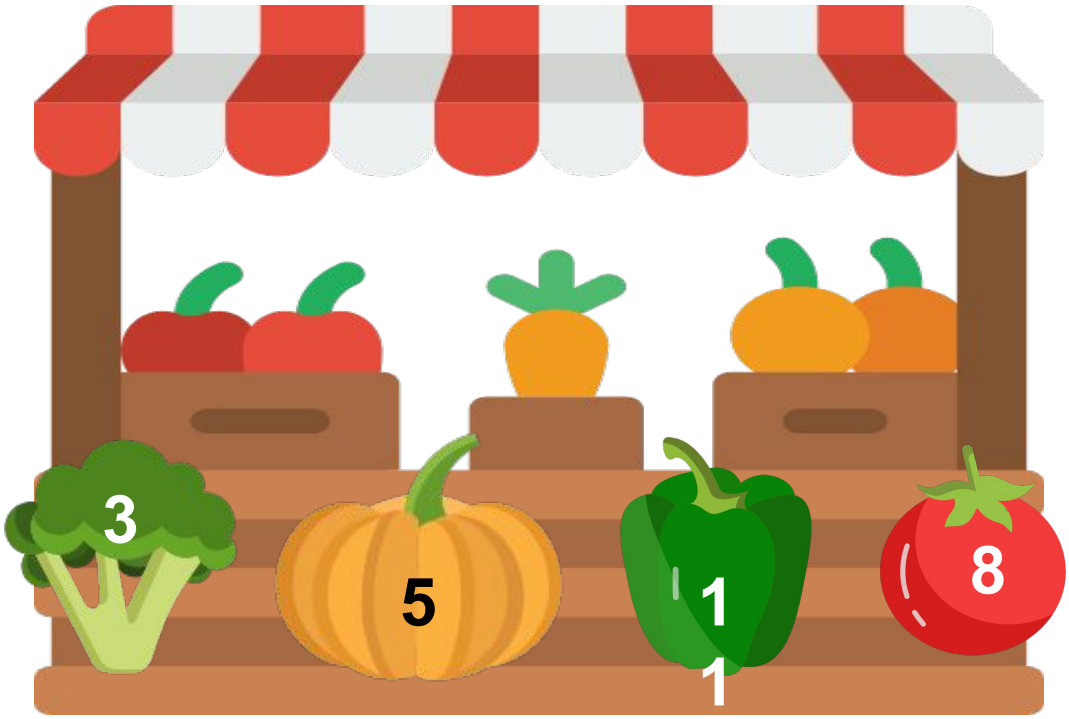

Write the name of the vegetables that contain the correct quotient.

1. $50 \div 10$ _____

2. $32 \div 4$ _____

3. $66 \div 6$ _____

4. $27 \div 9$ _____

MIXED FRUITS AND VEGGIES

Illustrate each division sentence using fruits and vegetables.

$20 \div 4$

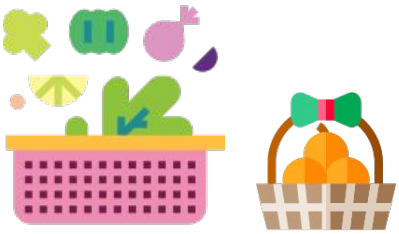

$15 \div 5$

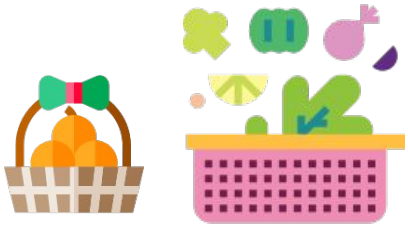

MAKING FAIR SHARE

Read each questions carefully. Write your solution and answer on the space provided.

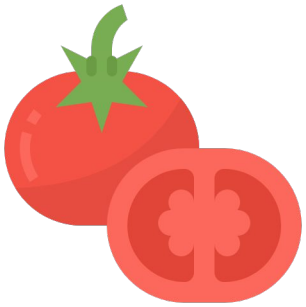

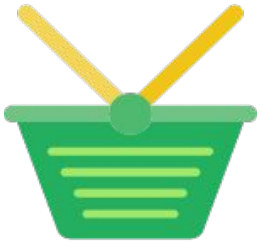

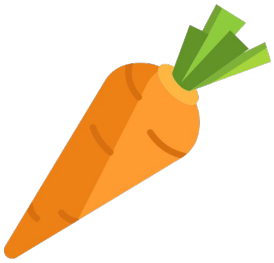

Mr. Smith bought 100 pieces of tomatoes. He needs to put all of it in 10 baskets. How many tomatoes does each basket should contain to fairly distribute all of the tomatoes?

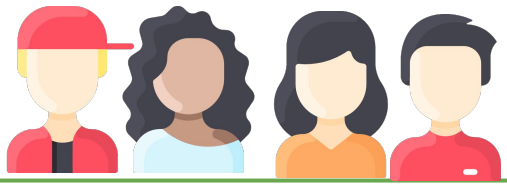

Mr.Farmer harvested 48 kilos of carrots. He has four customers to sell his products equally. Given that, how many kilos of carrots should each customer receive?

SOLVING WITH APPLES

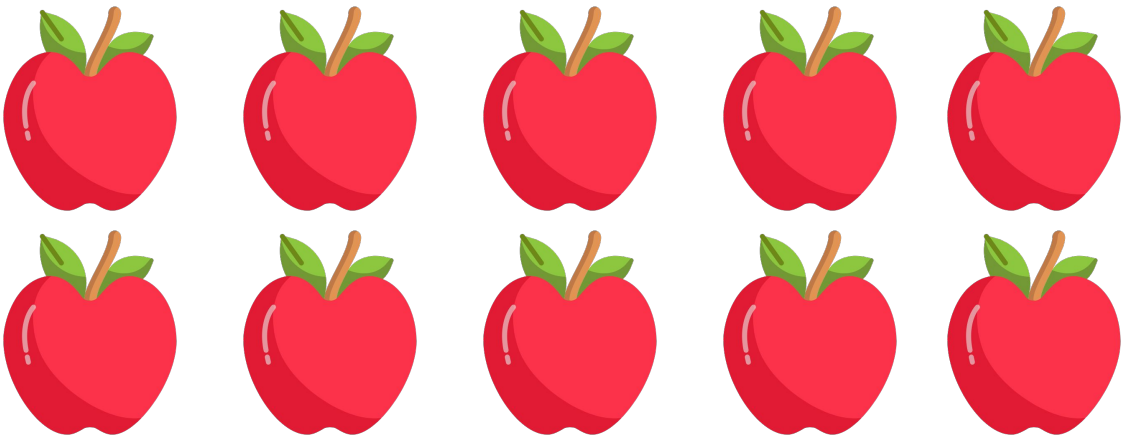

Solve for the quotient of the following items. Cut and paste the apples below to show your answer.

40 ÷ 10

54 ÷ 9

ANSWER GUIDE

Activity 1

1. 5 apples per basket
2. 5 lychees per basket

Activity 2

1. 2
2. 3
3. 4
4. 2

Activity 3

1. 24 ÷3 = 8
2. 16 ÷2 = 8
3. 18 ÷2 = 9

Activity 4

1. 4, tomato
2. 6, mango
3. 5, lychee
4. 7, avocado

Activity 5

1. The set of watermelons should create 6 equally divided groups.
2. The set of lychees should create 3 equally divided groups.

ANSWER GUIDE

Activity 6

- Divisor
- Dividend
- Divide

Activity 7

1. 5, pumpkin
2. 8, tomato
3. 11, bell pepper
4. 3, brocolli

Activity 8

Answers may vary.

Activity 9

1. 10 tomatoes
2. 12 kilos each

Activity 10

1. 4
2. 6

Copyright Notice

This resource is licensed under the Creative Commons Attribution-NonCommercial 4.0 International license.

You are free to:

- **Share** — copy and redistribute the material in any medium or format
- **Adapt** — remix, transform, and build upon the material

Under the following terms:

- **Attribution** — You must give appropriate credit, provide a link to the license, and indicate if changes were made. You may do so in any reasonable manner, but not in any way that suggests the licensor endorses you or your use.
- **NonCommercial** — You may not use the material for commercial purposes.

For more information on this license, visit the following link:

http://creativecommons.org/licenses/by-nc/4.0/

Where possible, free-use images are sourced from online repositories such as Wikipedia and Wikimedia Commons. References and sources for images are provided in the speaker notes section of this document.

Thank you!

Thank you

Thank you so much for purchasing and downloading this resource.

We hope it has been useful for you in the classroom and that your students enjoy the activities.

For more teaching and homeschooling resources like this, don't forget to come back and download the new material we add every week!

Thanks for supporting **Helping With Math**. We can provide teachers with low-cost, high-quality teaching and homeschooling resources because of our loyal subscribers and hope to serve you for many years to come.

- The Entire Helping With Math Team :)