Helping With Math

Addition of Numbers within 10

KINDERGARTEN

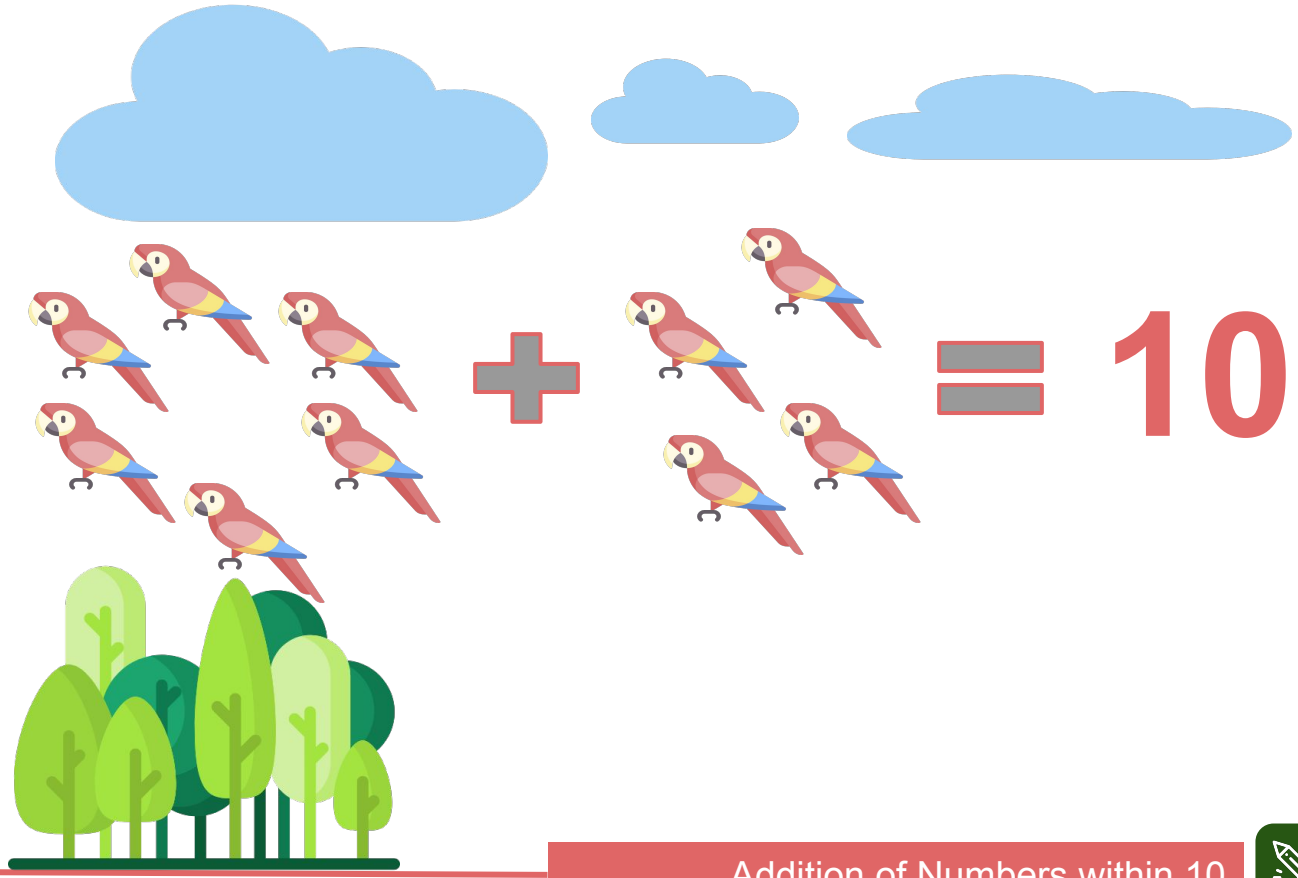

Addition means altogether, counting of two groups of objects and finding how many in all. Numbers are used to count, to measure, and to compare things. We start counting things from 1. The numbers 1, 2, 3, 4, ... are called counting numbers.

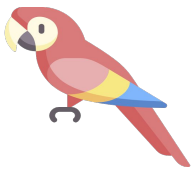

How many birds are there in all?

1

One

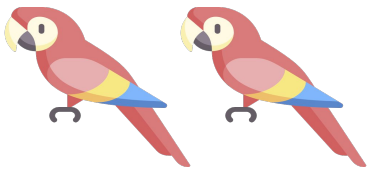

2

Two

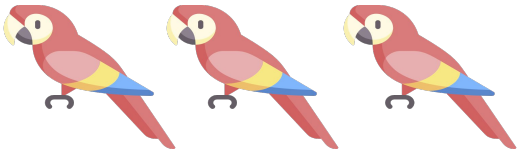

3

Three

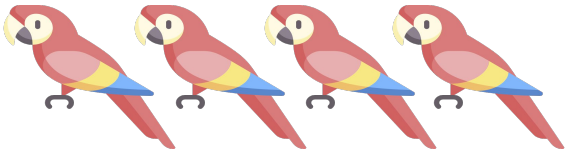

4

Four

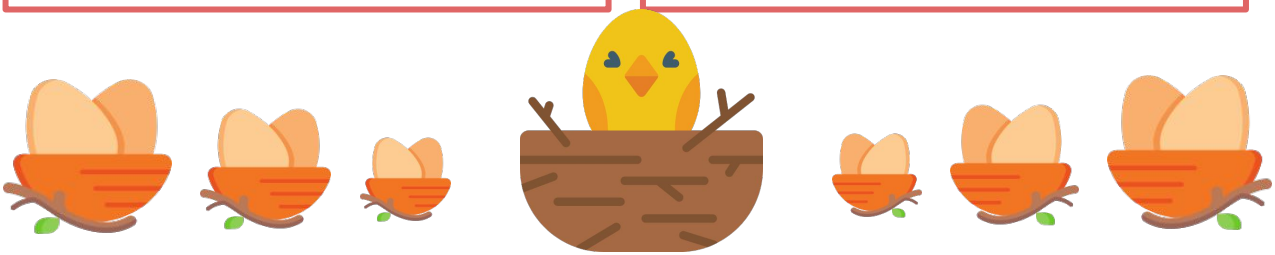

How many birds are there in all?

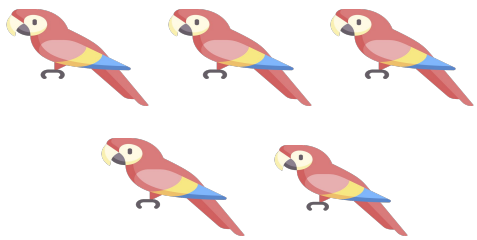

5

Five

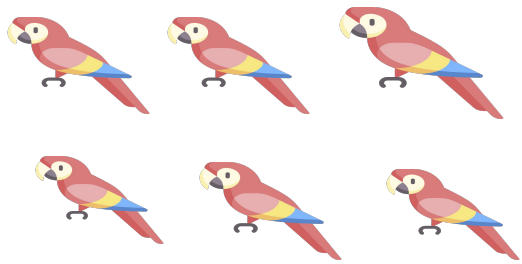

6

Six

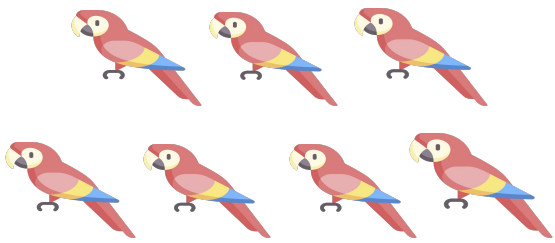

7

Five

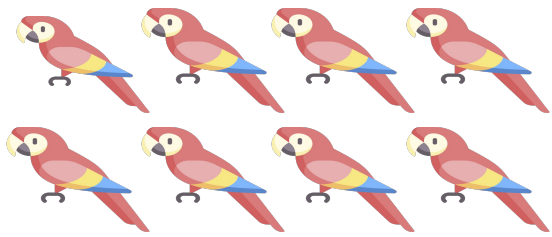

8

Eight

Counting 1 to 10

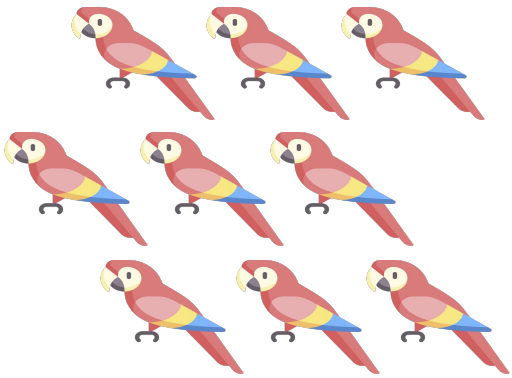

How many birds are there in all?

9

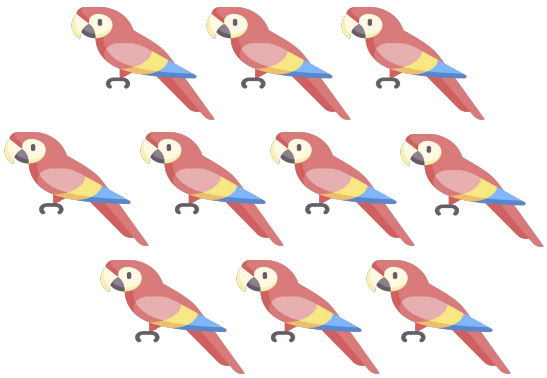

Nine

10

Ten

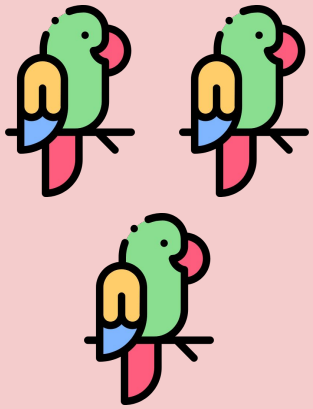

PLUS

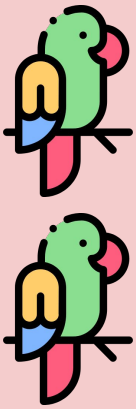

IS 5

EXAMPLES OF ADDING NUMBERS

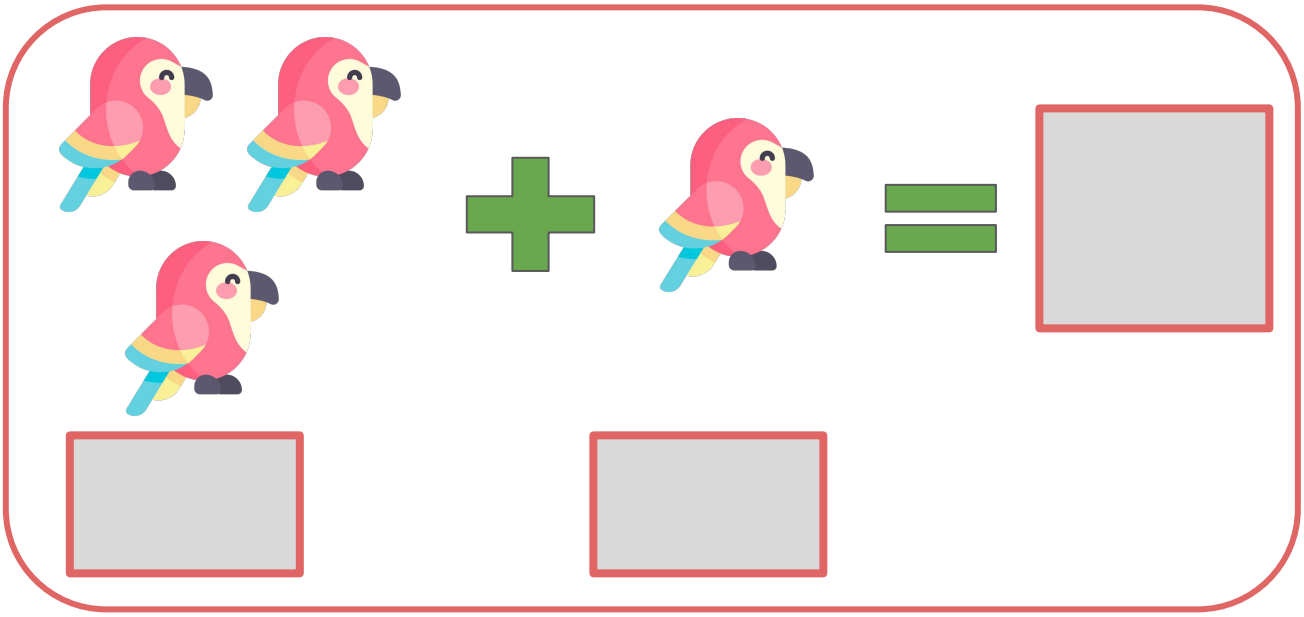

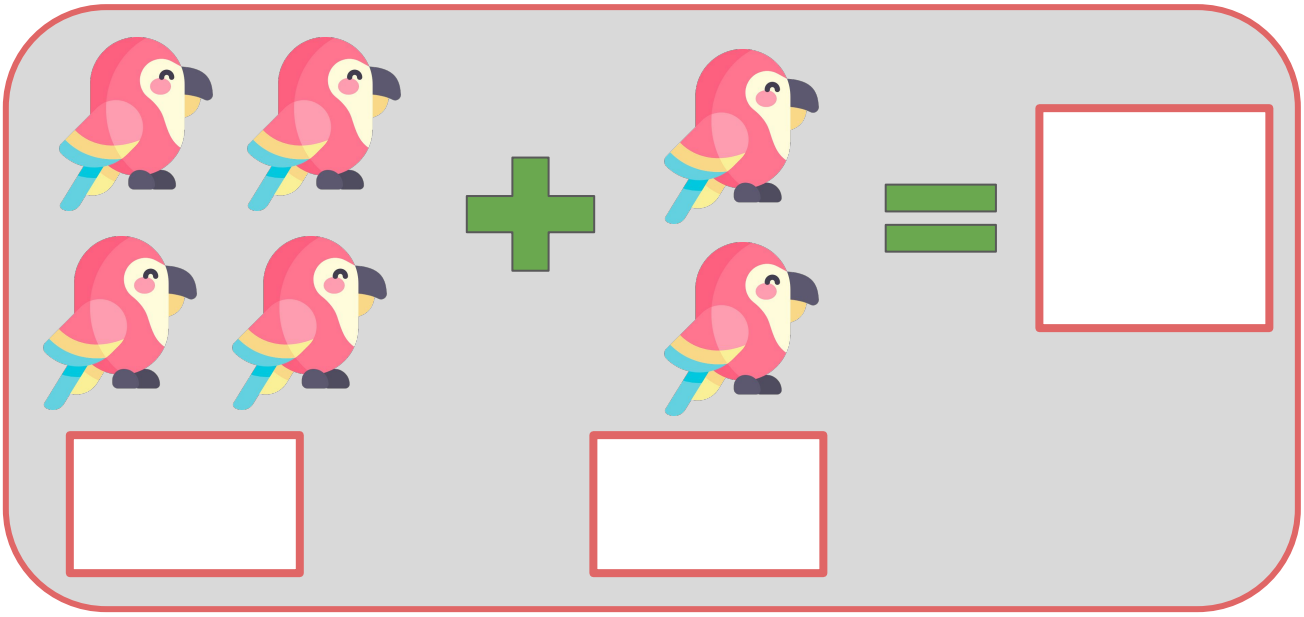

Count the number of birds and write your answer in words. Write how many birds are there in all.

TABLE OF ACTIVITIES

1. Mother Bird
2. Finding the Bird’s Babies
3. The Bird’s House
4. Tweety and Chirpie’s Families
5. The Bird’s Cage
6. Coloring Birds
7. Head Count
8. Drawing Birds and Eggs
9. Bird’s Sum
10. Looking At Your Window

MOTHER BIRD

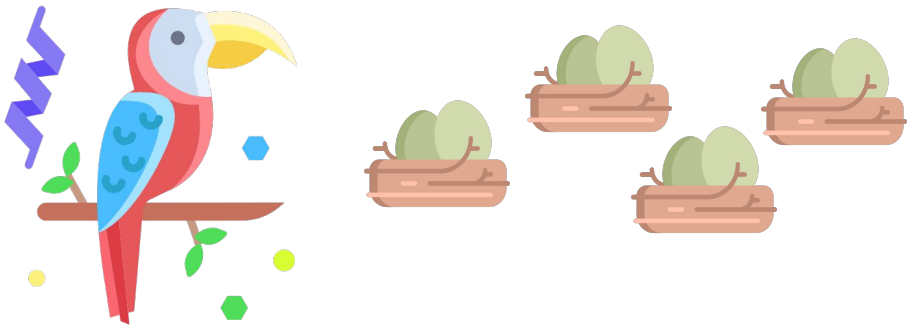

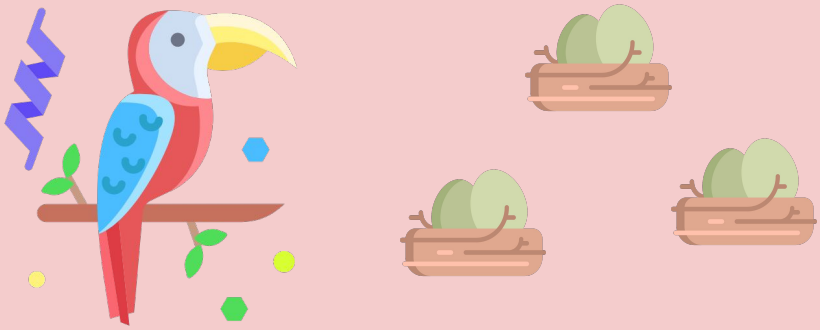

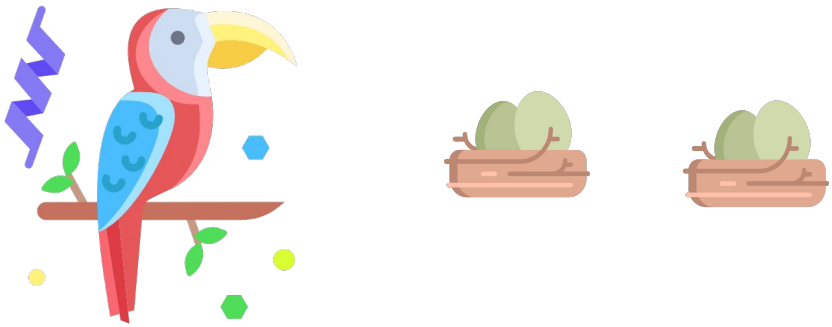

Help Mother Bird to count the number of eggs in her nest.

FINDING THE BIRD'S BABIES

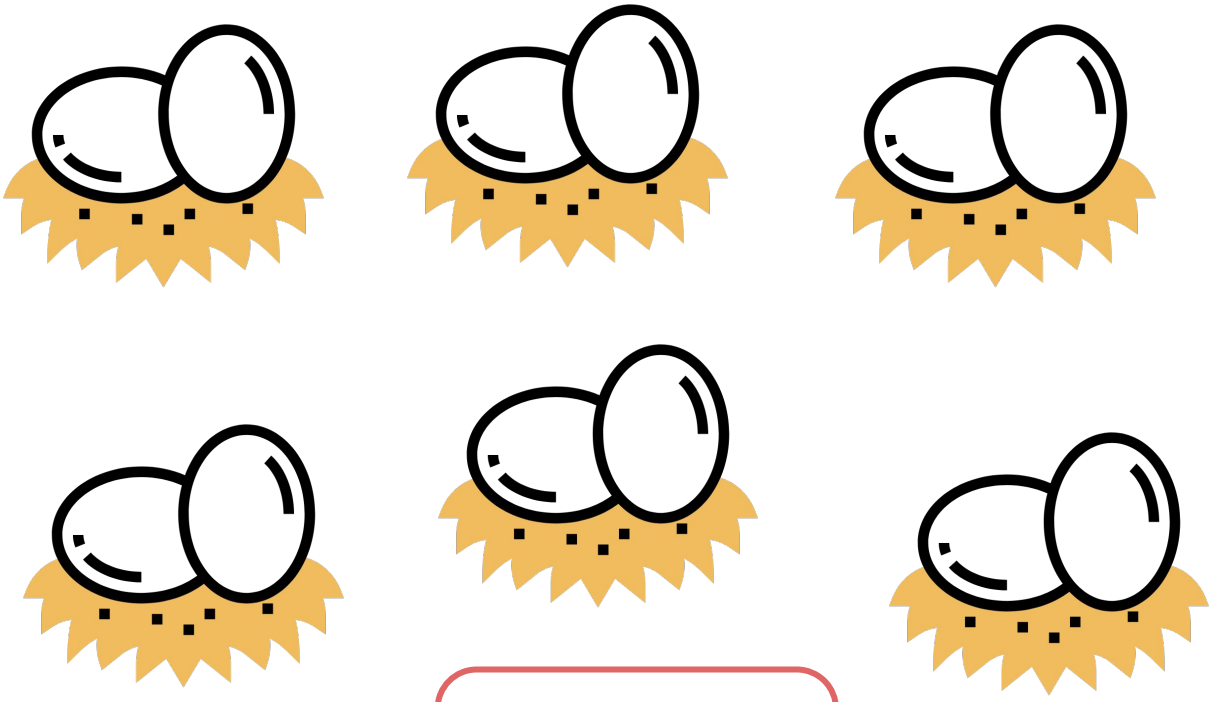

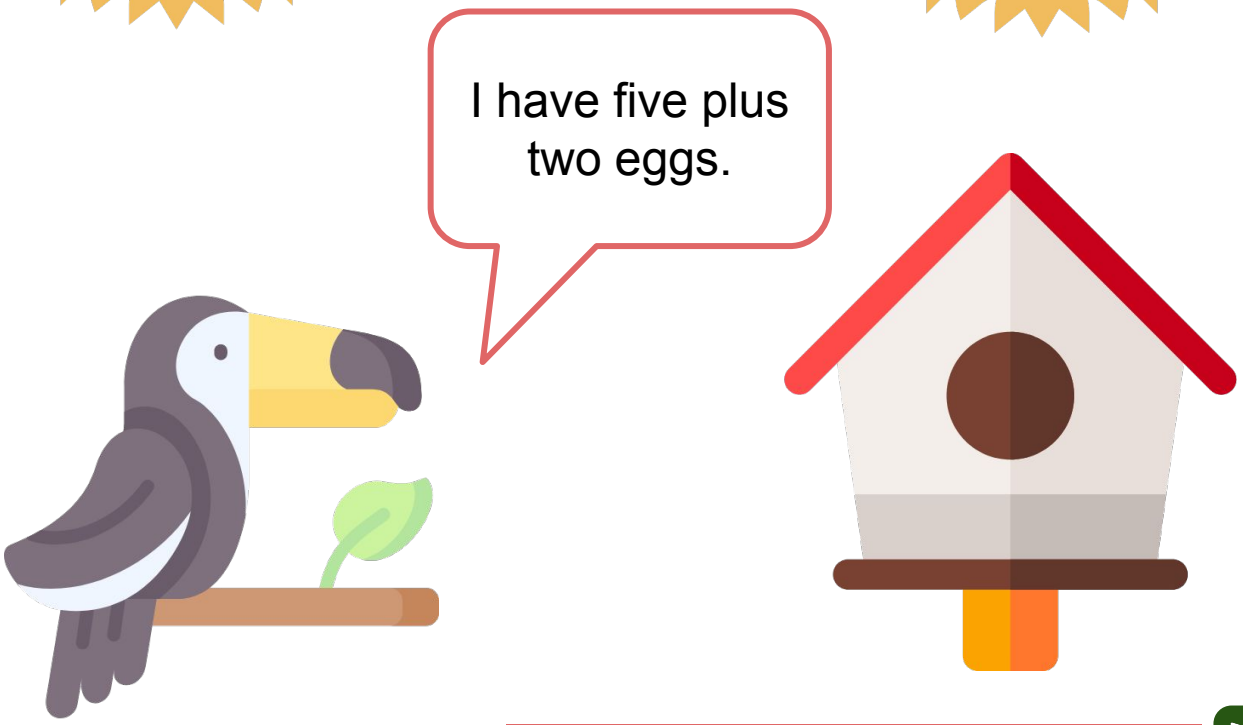

How many eggs does the bird have? Color them!

THE BIRD'S HOUSE

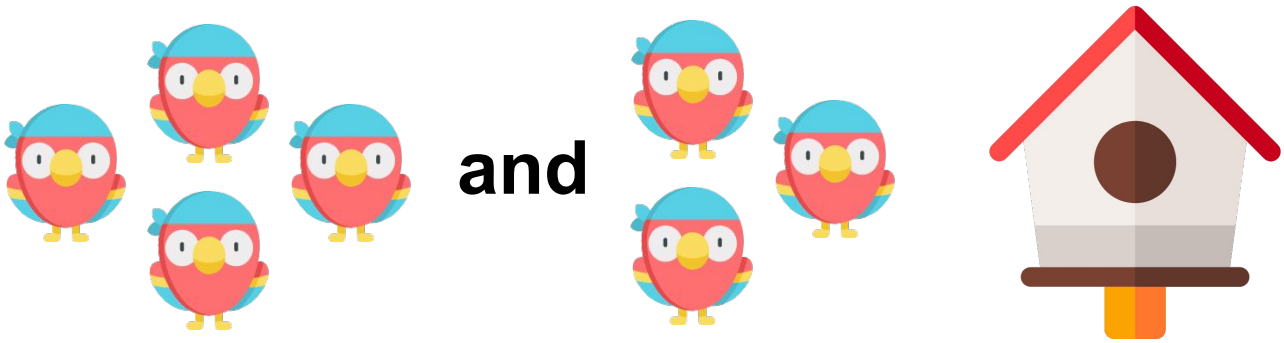

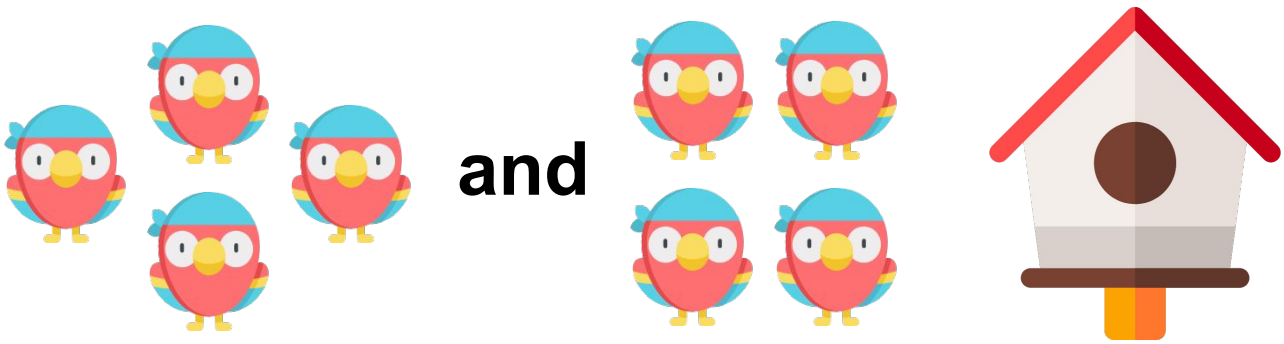

Get the total number of the birds then write your answer in words.

TWEETY AND CHIRPIE'S FAMILIES

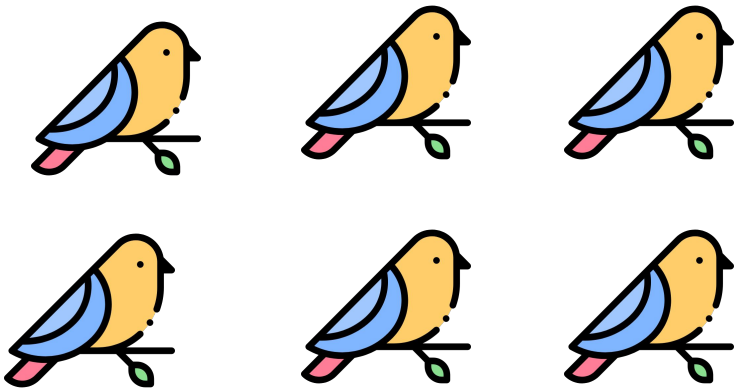

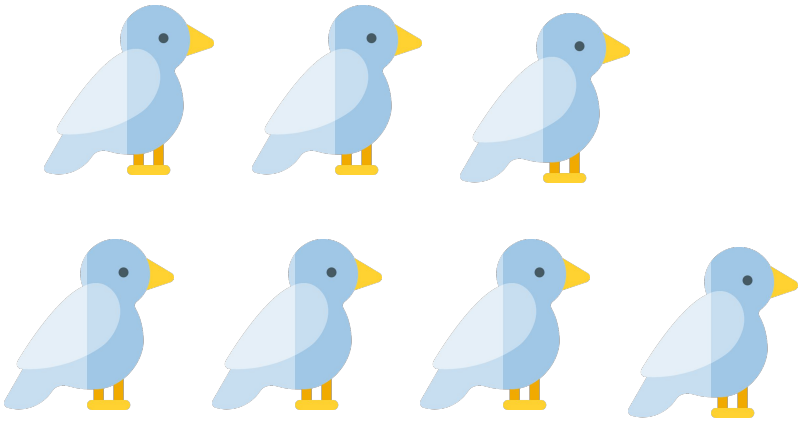

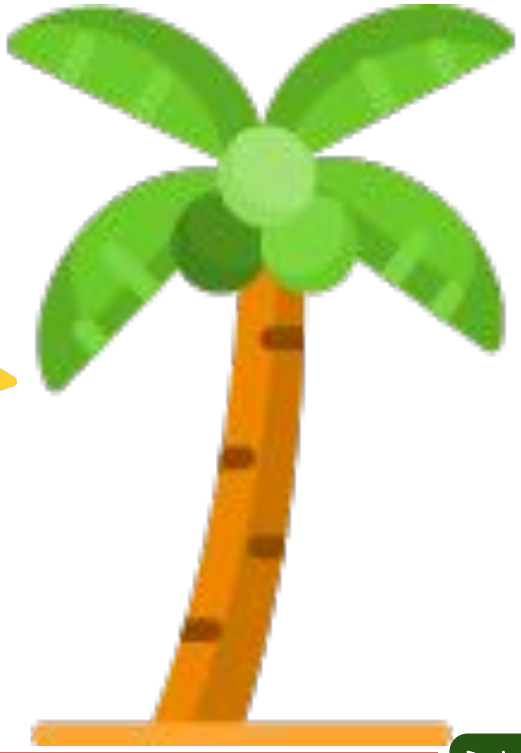

Tell how many birds are there. Which family has more members? Encircle them.

THE BIRD'S CAGE

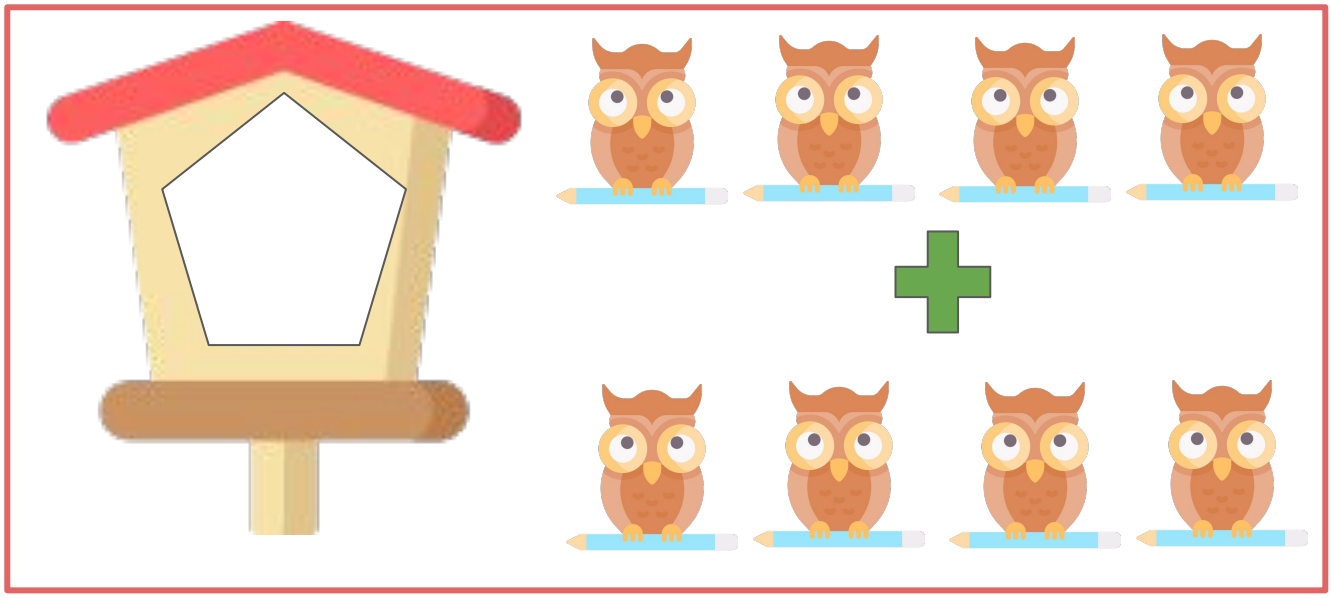

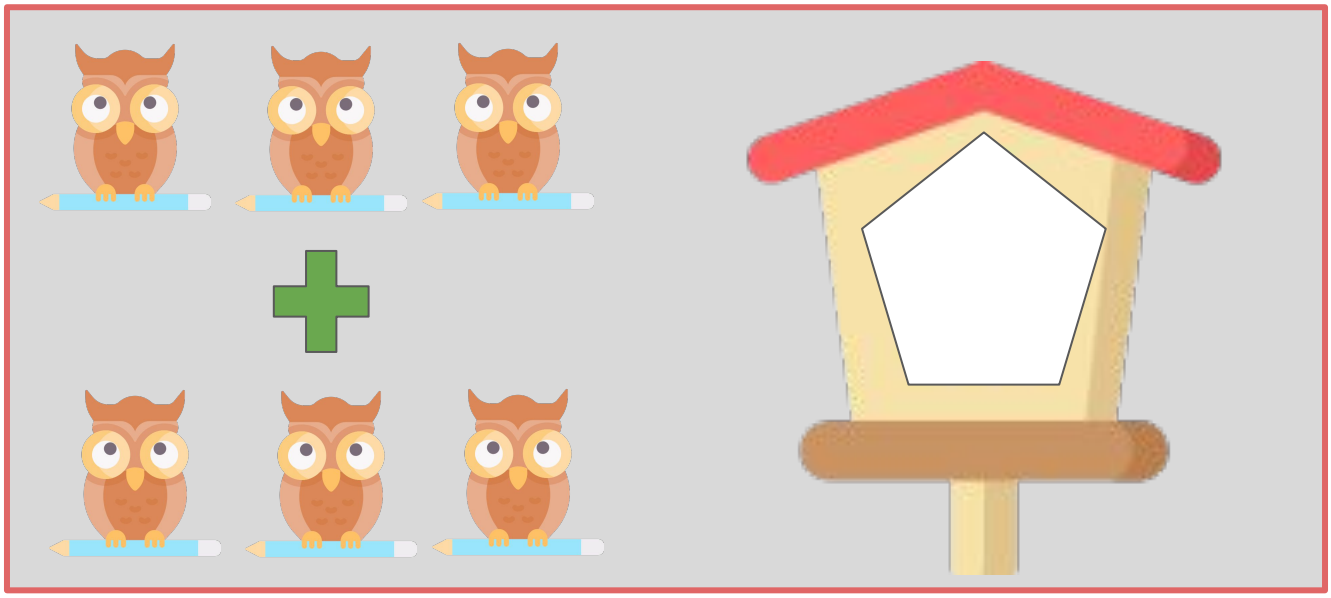

How many birds are there in all? Write your answer on the bird cage.

COLORING BIRDS

Add the numbers then color the number of birds that corresponds to your answer.

3 + 1

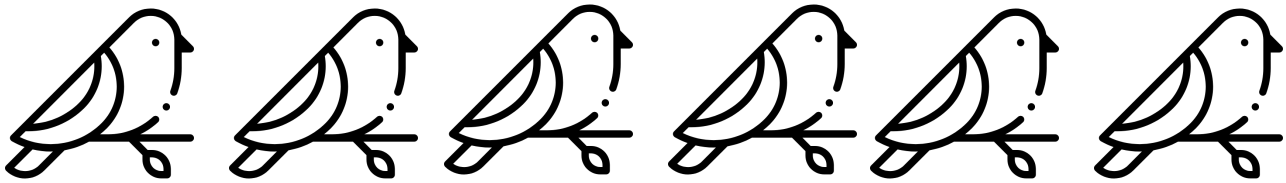

4 + 2

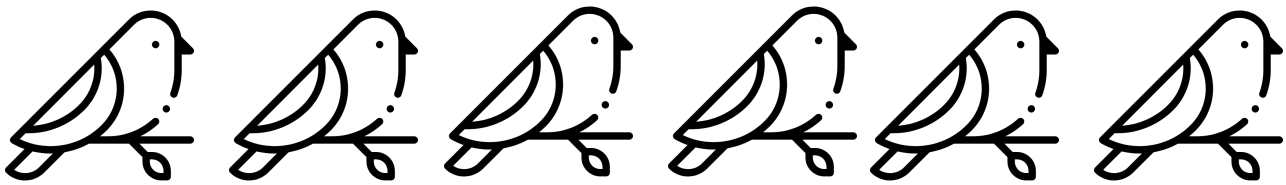

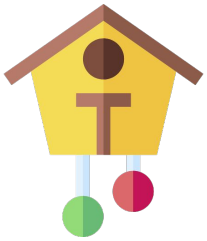

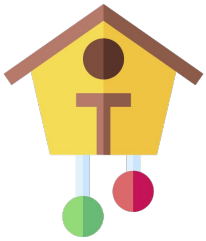

HEAD COUNT

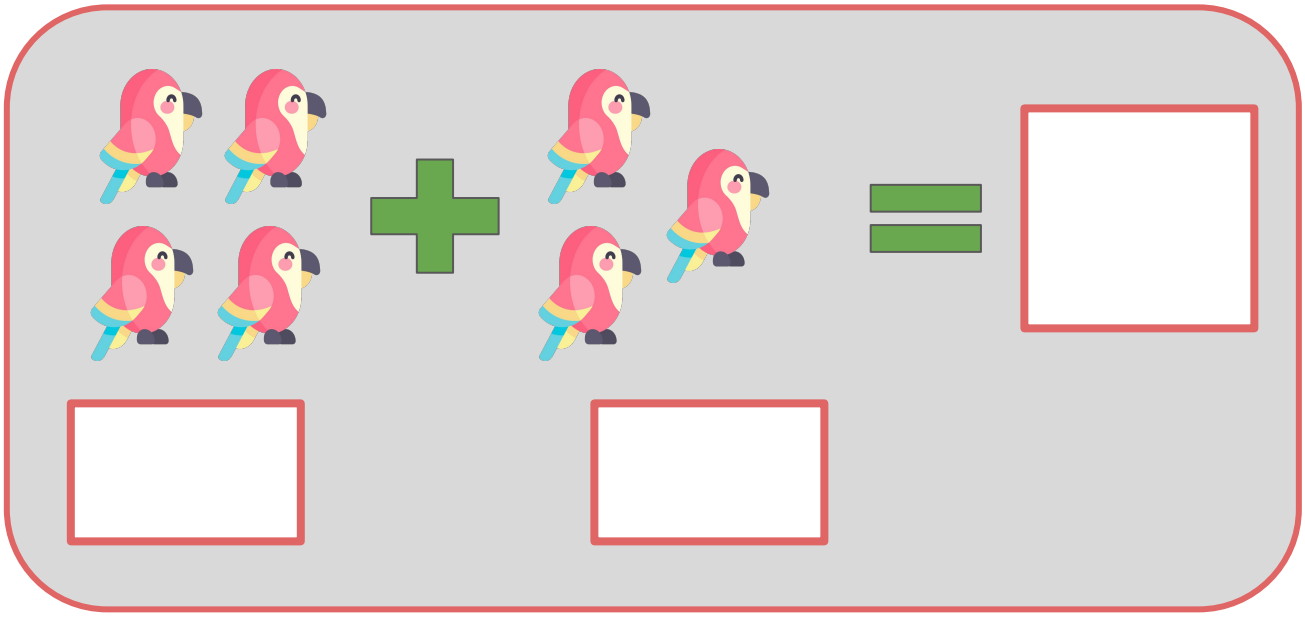

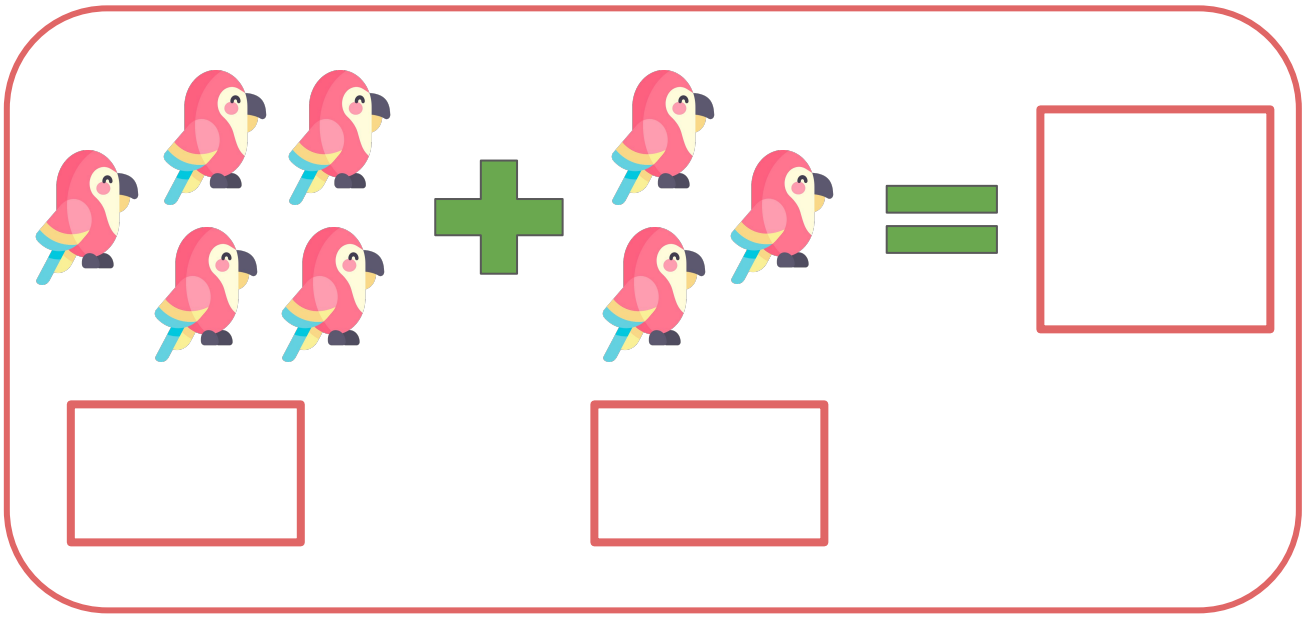

Count the number of birds and write your answer in words. Write how many birds are there in all.

DRAWING BIRDS AND EGGS

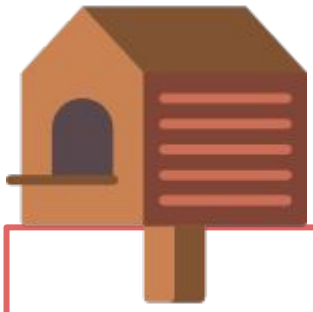

Read each addition sentence. Draw birds or eggs to show your answer.

What is the answer if there are two birds on the left side of the tree and four birds on the right side?

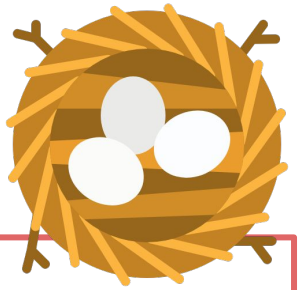

How many eggs are there in all if there are six hatched eggs and another two on the next day?

BIRDS SUM

Add the numbers then color the number of birds that corresponds to your answer.

5 + 2

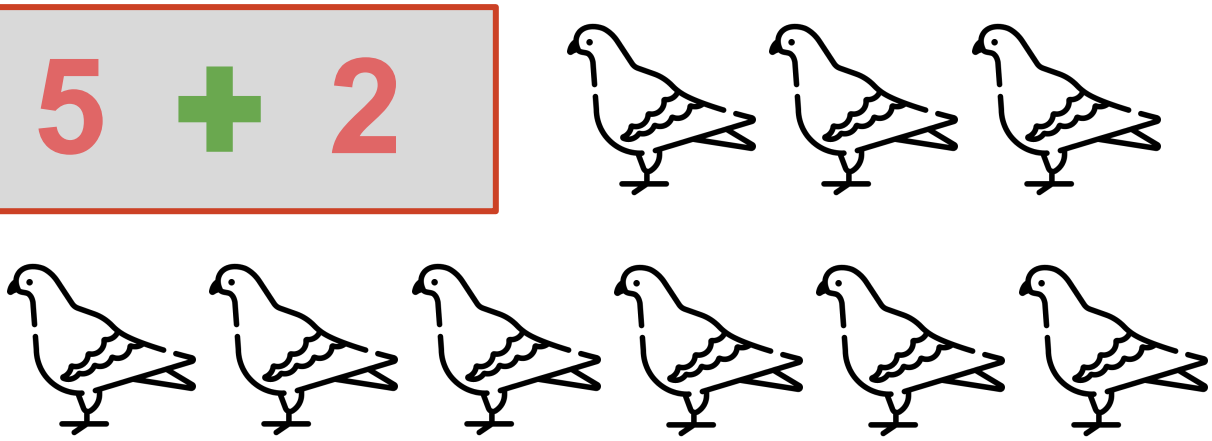

4 + 4

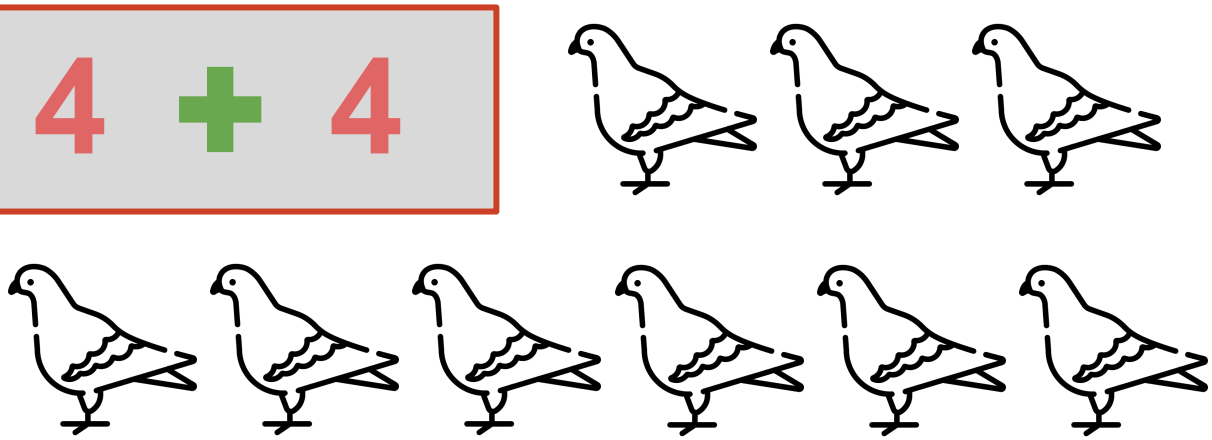

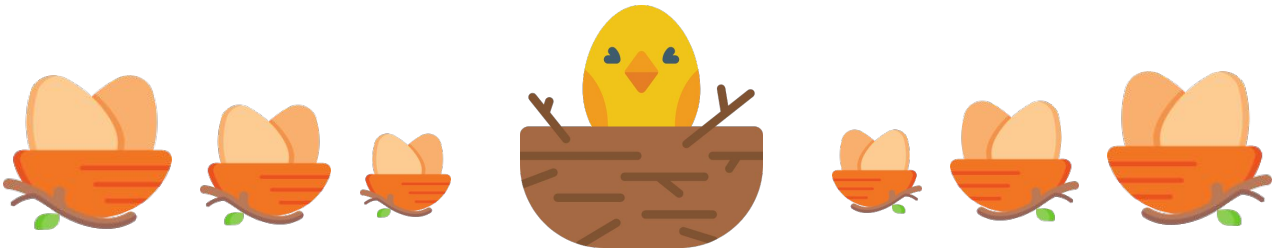

LOOKING AT YOUR WINDOW

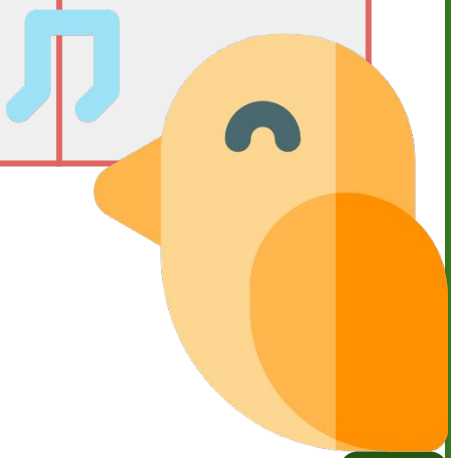

Read and do the following tasks.

Day	Number of birds I saw in the morning	Number of birds I saw in the afternoon	Total

Copyright Notice

This resource is licensed under the Creative Commons Attribution-NonCommercial 4.0 International license.

You are free to:

- **Share** — copy and redistribute the material in any medium or format
- **Adapt** — remix, transform, and build upon the material

Under the following terms:

- **Attribution** — You must give appropriate credit, provide a link to the license, and indicate if changes were made. You may do so in any reasonable manner, but not in any way that suggests the licensor endorses you or your use.
- **NonCommercial** — You may not use the material for commercial purposes.

For more information on this license, visit the following link:

http://creativecommons.org/licenses/by-nc/4.0/

Where possible, free-use images are sourced from online repositories such as Wikipedia and Wikimedia Commons. References and sources for images are provided in the speaker notes section of this document.

Thank you!

Thank you

Thank you so much for purchasing and downloading this resource.

We hope it has been useful for you in the classroom and that your students enjoy the activities.

For more teaching and homeschooling resources like this, don't forget to come back and download the new material we add every week!

Thanks for supporting **Helping With Math**. We can provide teachers with low-cost, high-quality teaching and homeschooling resources because of our loyal subscribers and hope to serve you for many years to come.

- The Entire Helping With Math Team :)