SETScholars Math Worksheet

Class / Year / Grade 1 – Worksheet 42

Understanding Tens and Ones

Every digit of a number has value based on its place or position. Shown using the example below how important place value of a digit is to understand the value of a whole number. 23 means there are 2 sets of 10's and 3 sets of ones. The representation simply shows how to perfectly illustrate the value of a digit based on its place or position.

2 in 23 is TENS

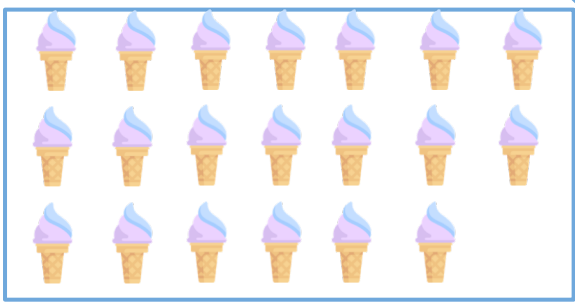

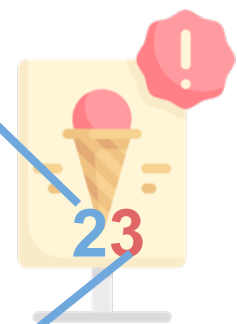

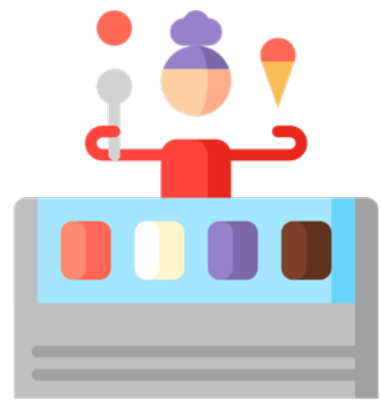

3 in 23 is ONES

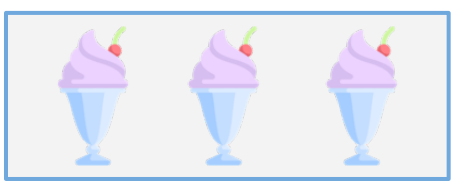

Place value is a **value** represented by a digit in a **number** on the basis of its position in the number.

SHOWING RELATIONSHIPS BETWEEN PLACES AND POSITIONS

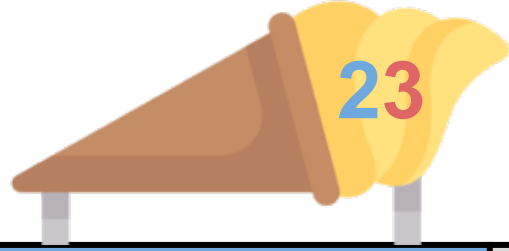

TENS	ONES
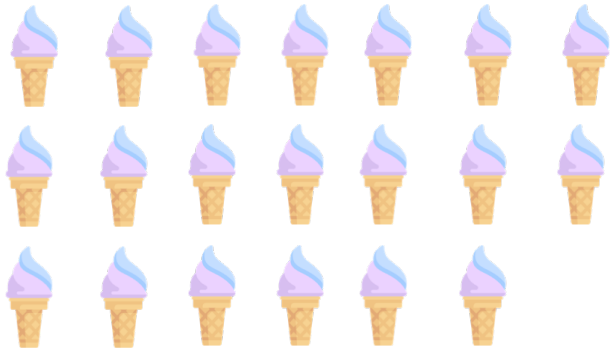	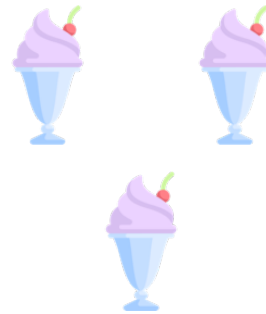

The place value of 2 = 20 The place value of 3 = 3

UNDERSTANDING TENS AND ONES

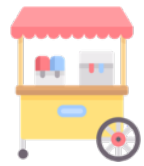

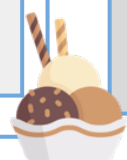

TENS

★ It is a set of 10 ones

(10,20,30,40,50,60, 70,80, or 90)

ONES

★ Units digit of a number is the digit in the one's place of the number

★ It is the rightmost digit of a number.

TWO-DIGIT NUMBER

- ➔ The smallest two-digit number is 10.
- ➔ In every two-digit number, there are two places:

  Tens - placed at the left side;
  ten times the original value

  Ones- placed at the right side;
  original value

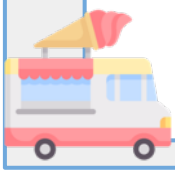

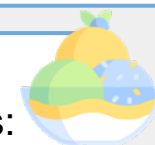

25

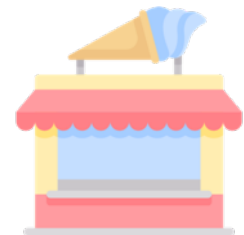

'25' means 20 TENS and 5 ONES

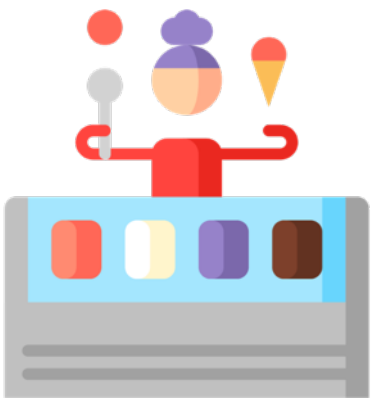

TENS	ONES
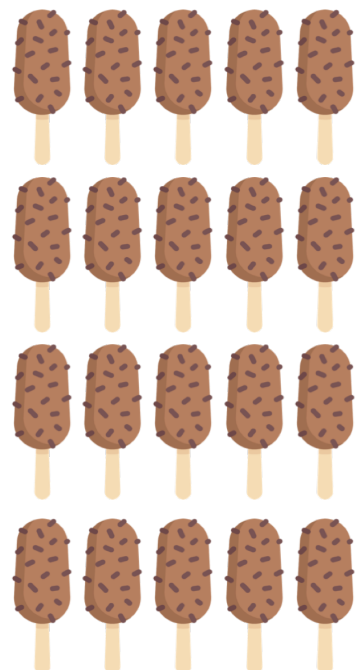	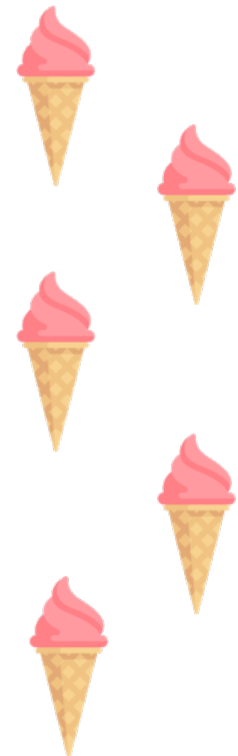

CAN YOU DRAW AN OBJECT THAT REPRESENTS THE TWO-DIGIT NUMBERS LISTED BELOW?

TENS	ONES

13

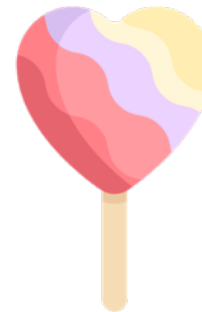

38

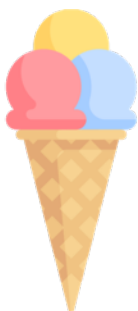

TENS	ONES

ICE CREAM VALUE

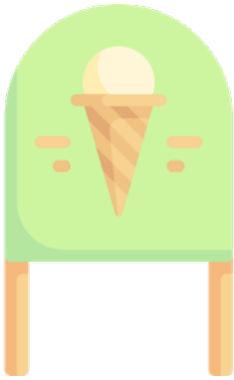

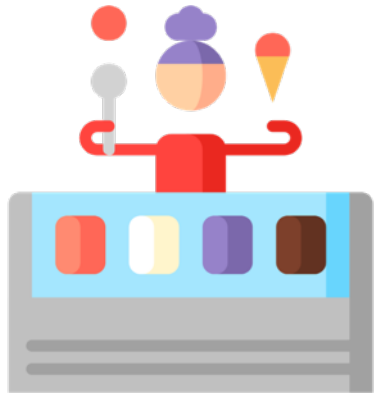

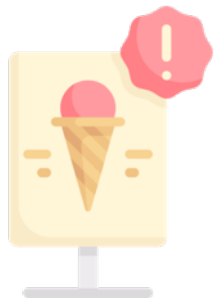

Help Cristina put a price on her ice creams! Place the correct tens and ones digits based on the given number.

1.

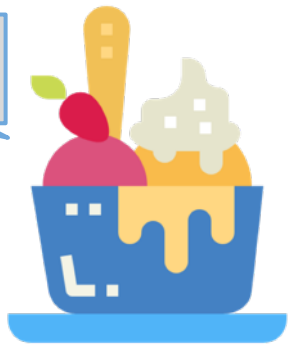

85

_____ tens _____ones

2.

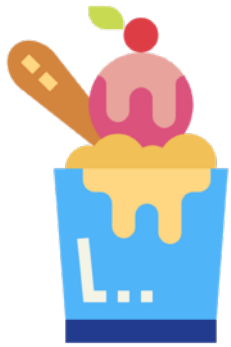

16

_____ tens _____ones

3.

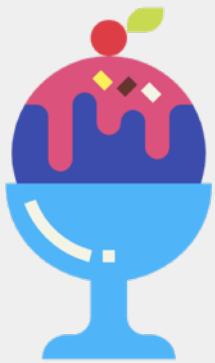

38

_____ tens _____ones

ICE CREAM RAFFLE

You are included in the ice cream raffle! Win an ice cream by writing the digit number for each tens and ones below.

1.

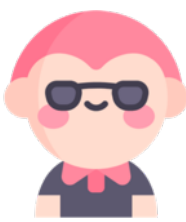

7 tens
+ 2 ones

2.

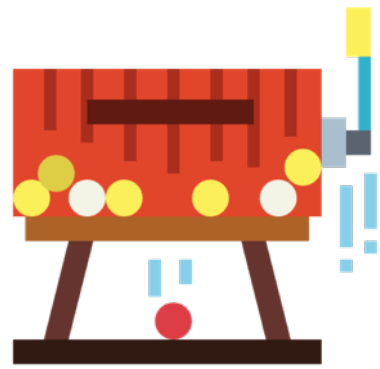

____tens
+ ___ ones

62

3.

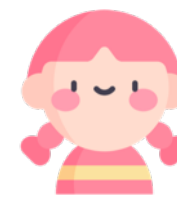

3 tens
+ 1 ones

4.

____ tens
+ ___ ones

56

FLAVORS OF THE MONTH

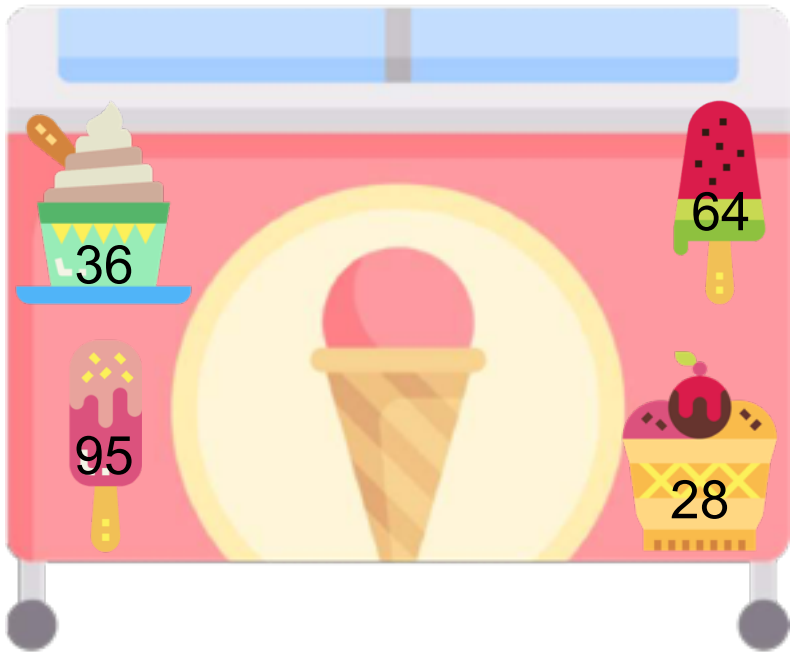

Here are some ice cream flavors for the month at the Ice Cream House! Match and connect the ones and tens to its corresponding digit number.

6 tens
and
4 ones

9 tens
and
5 ones

2 tens
and
8 ones

3 tens
and
6 ones

LET'S HAVE DESSERT

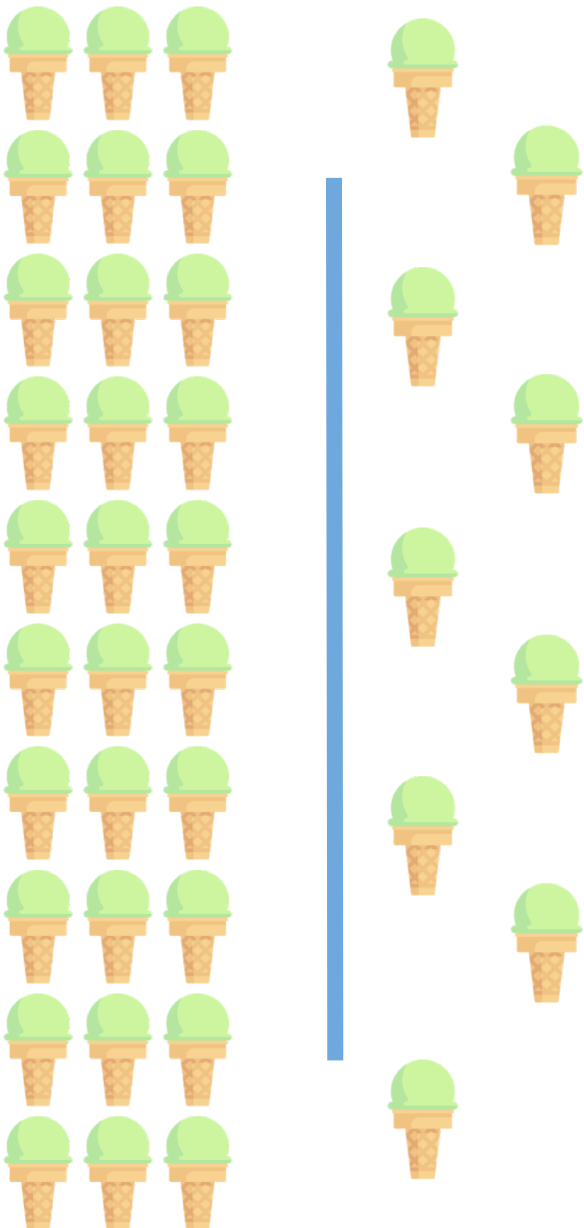

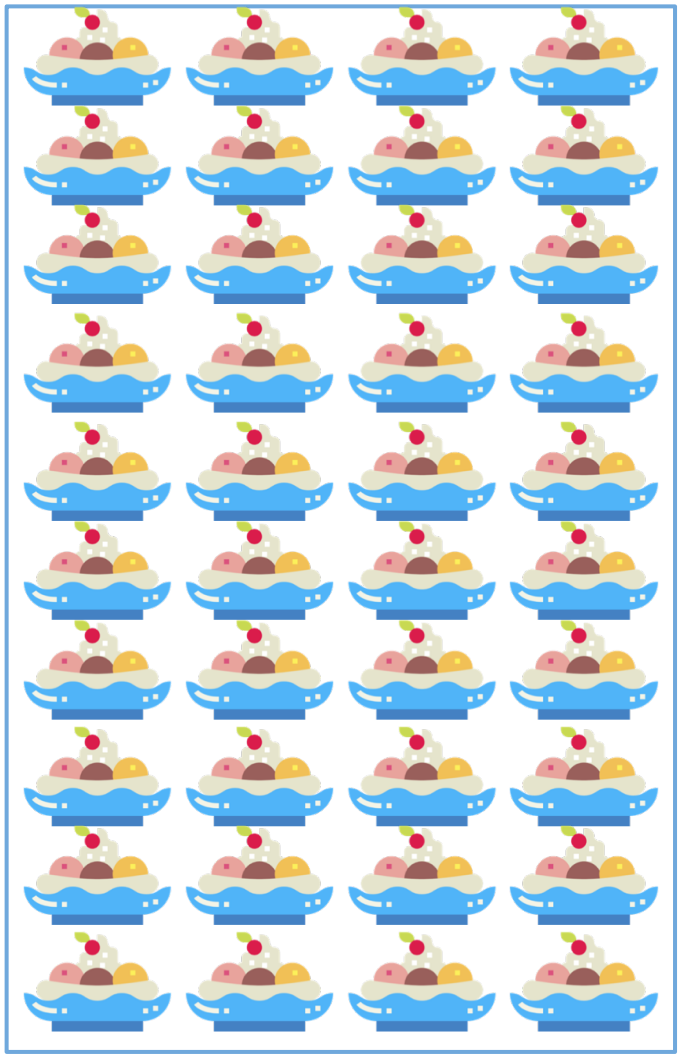

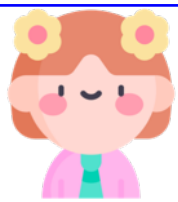

Join Mary in having and eating dessert! Count how many ice creams are there. Write your answer in number and word format.

SWEET TOOTH

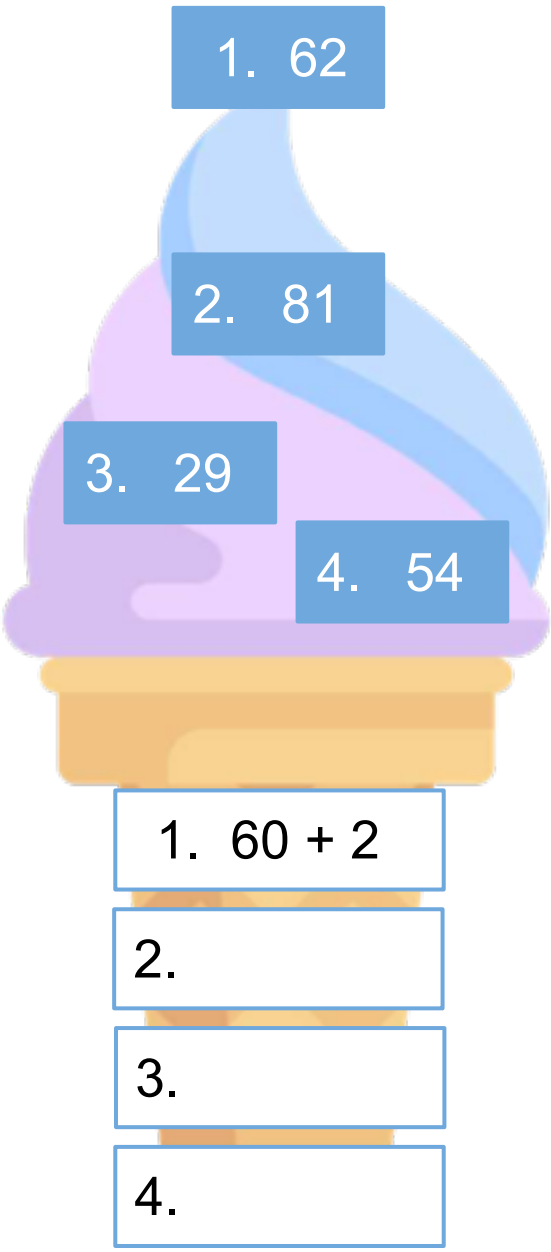

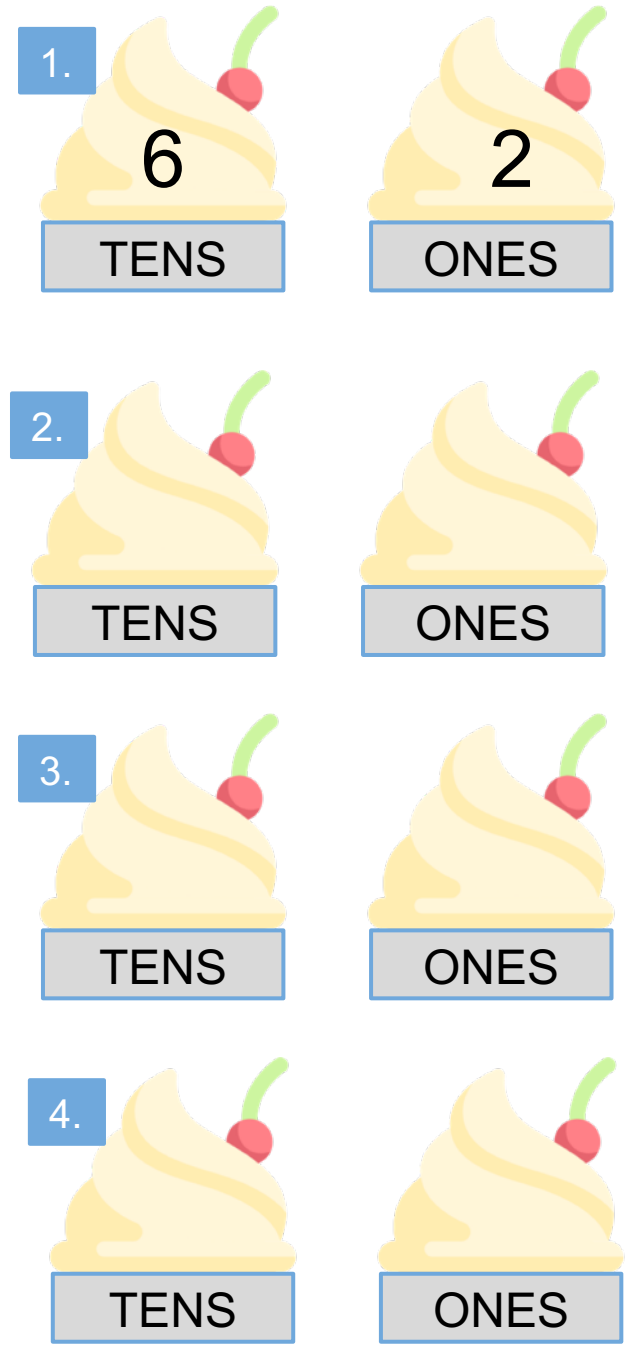

Time to have some sweets! Split the numbers below into tens and ones. The first item is done for you.

THE DESSERT LAND

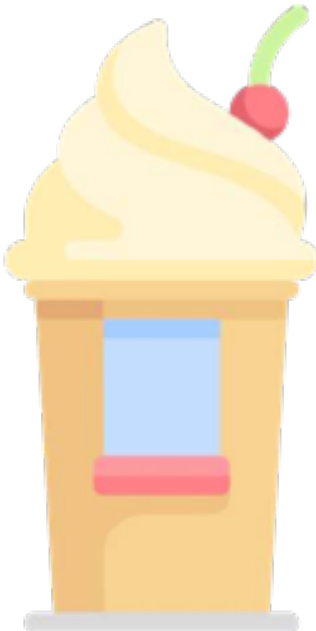

Help Carl reach the Dessert Land by filling the blanks with the correct answer. The first one is done for you.

4.

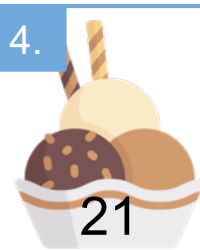

2 Is in the place

1 Is in the place

3.

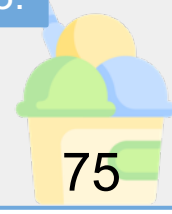

Is in the TENS place

Is in the ONES place

2.

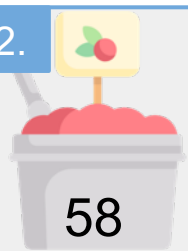

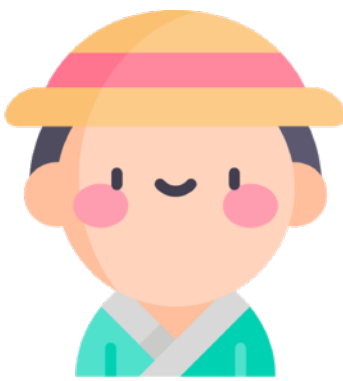

5 Is in the place

Is in the ONES place

1.

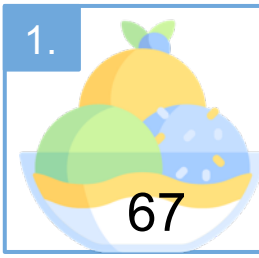

6 Is in the TENS place

7 Is in the ONES place

THE ICE CREAM TRUCK

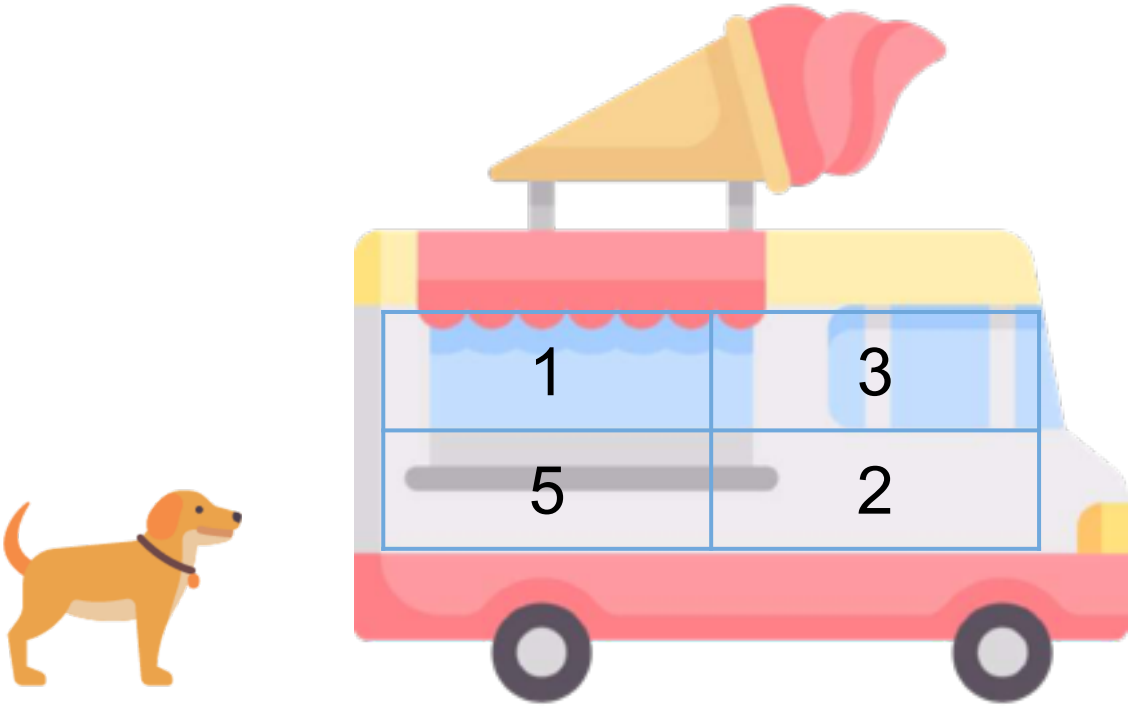

Here comes Chase's favorite Ice Cream Truck! Using the numbers below, create a two-digit number based on the given questions.

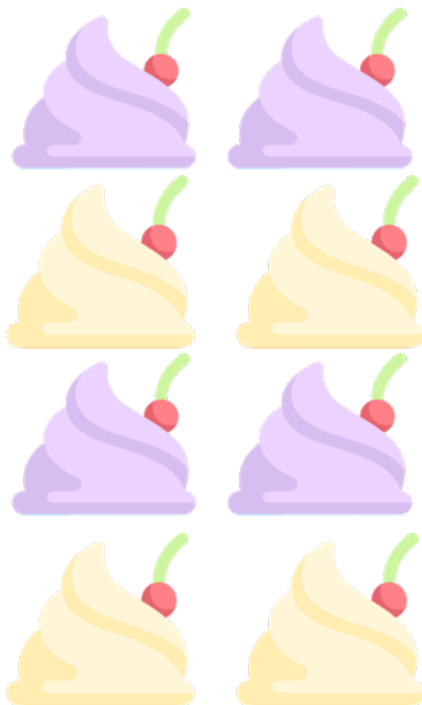

1. What is the smallest two-digit number you can create?
2. What is the largest two-digit number you can create?
3. What is the smallest two-digit number you can create that has 1 in the ones place?
4. What is the largest two-digit number you can create that has 3 in the tens place?

THE ICE CREAM HOUSE

The Ice Cream House will open soon! You are tasked to paint the building. Write the value of the digit that is highlighted. Afterwards, color the house with the shade of your choice. The first item is done for you.

1. 63

2. 27

3. 83

4. 86

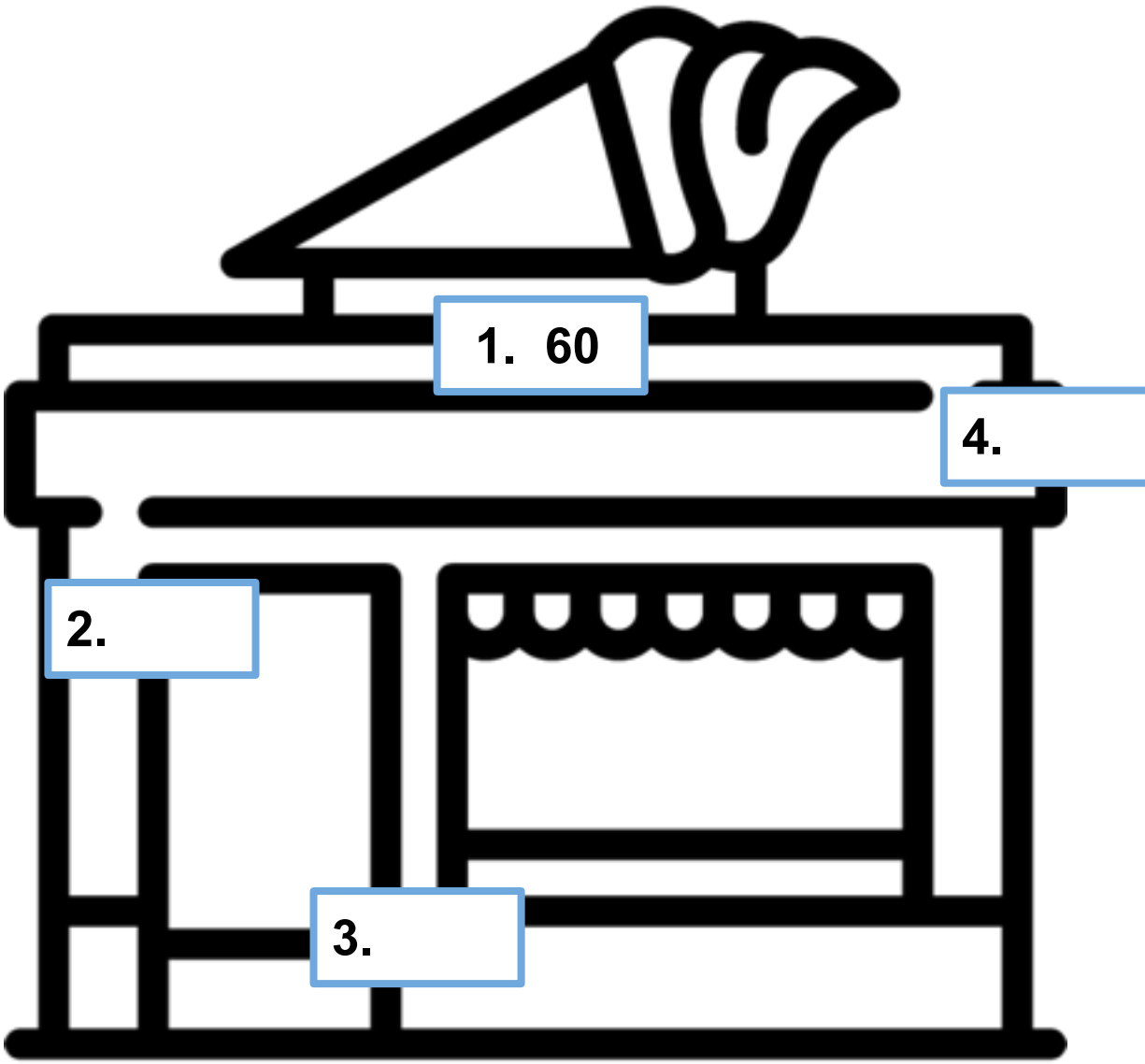

ICE CREAM MENU

Here are the flavors to choose from! Read and analyze the statements. You can choose your answer on the provided choices.

1.

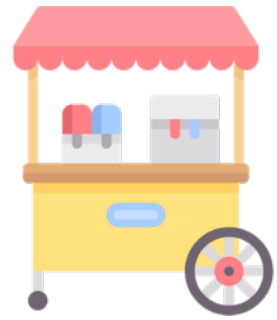

I am more than 10 but less than 20

54 **70**

15 **88**

2. I am 20 less than 74

3.

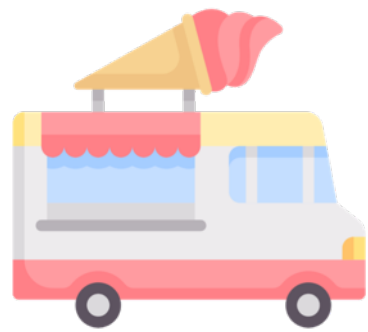

I am the largest number

FLAVOR SUGGESTIONS AND THOUGHTS

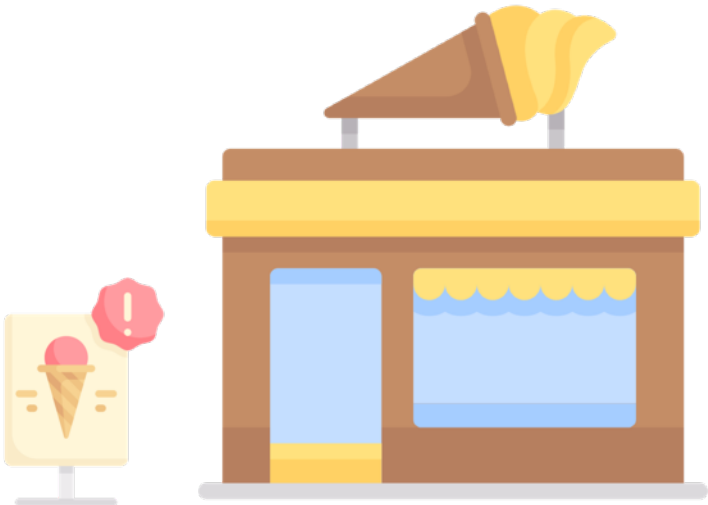

It's time to write your suggestions and thoughts about the ice cream flavors. Simply answer the following questions.

Is the topic about place value of a 2-digit number easy or hard for you? Why? And, what can you do to understand this lesson more? Give 2 simple ways.

_____

_____

_____

_____

_____

_____

_____

_____