SETScholars Math Worksheet

Class / Year / Grade 1 – Worksheet 26

Comparing Data using ‘less’ and ‘more’

To compare means to examine the differences between numbers, quantities or values. Comparing helps one decide which one has more or less value with another quantity.

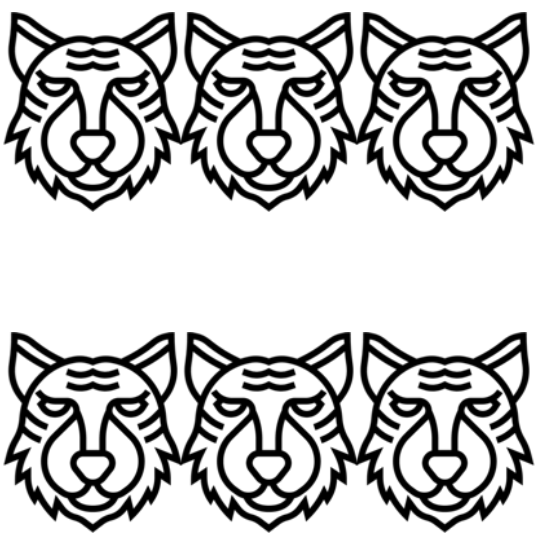

More

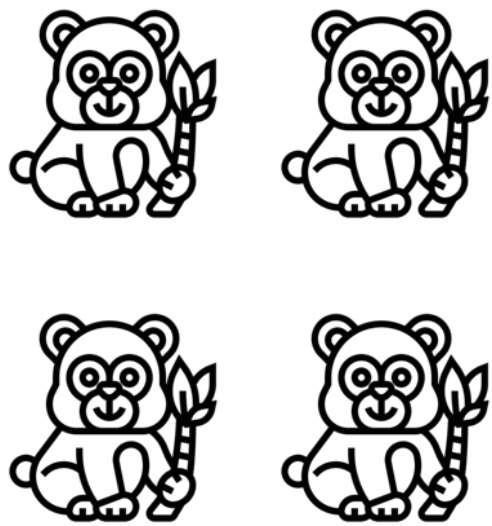

Less

Using more or less

More

Use **more** to indicate that there is a greater amount of something when compared to other groups or units.

More

Use **less** to indicate that there is a smaller amount of something when compared to other groups or units.

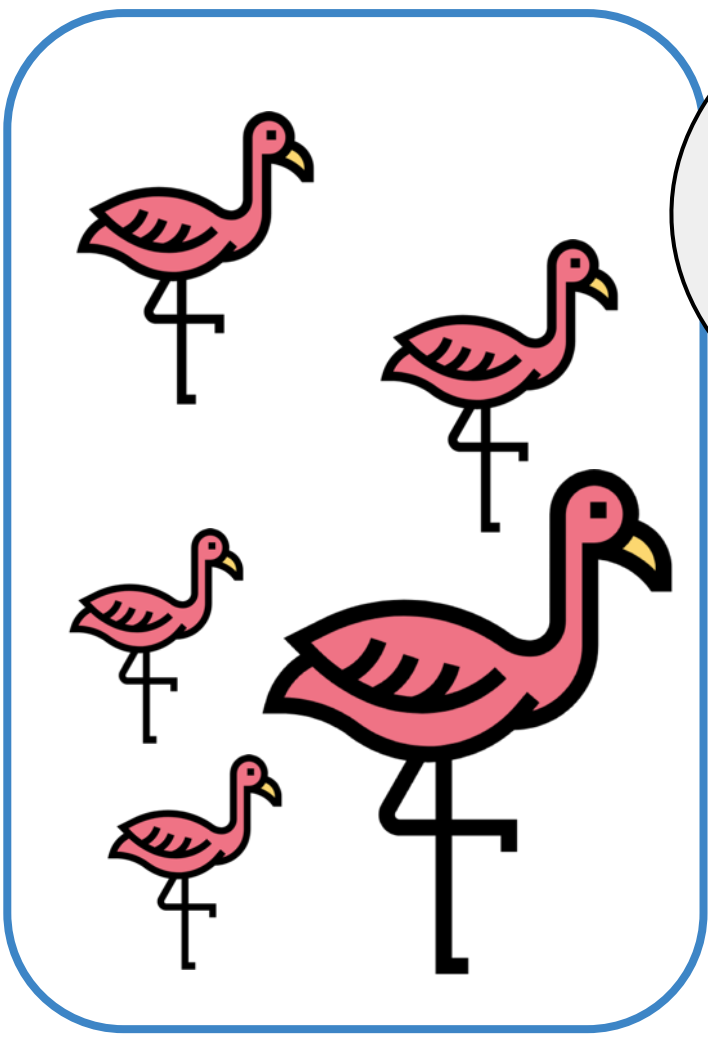

The animals in our group are lesser compared to them!

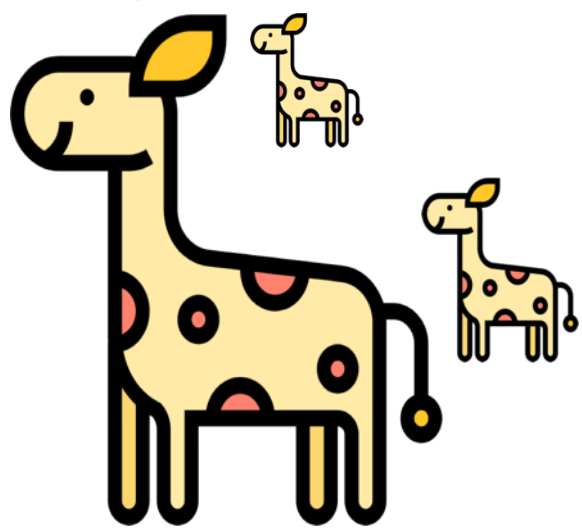

Cross out the group that has more number of animals.

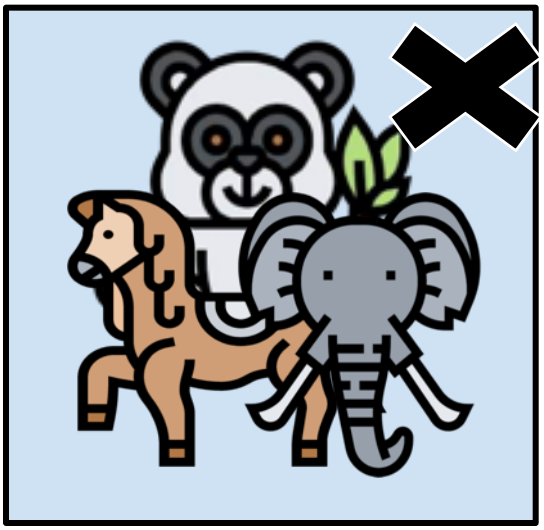

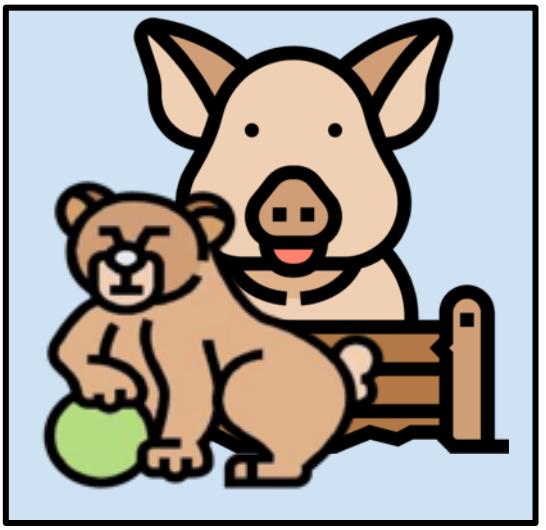

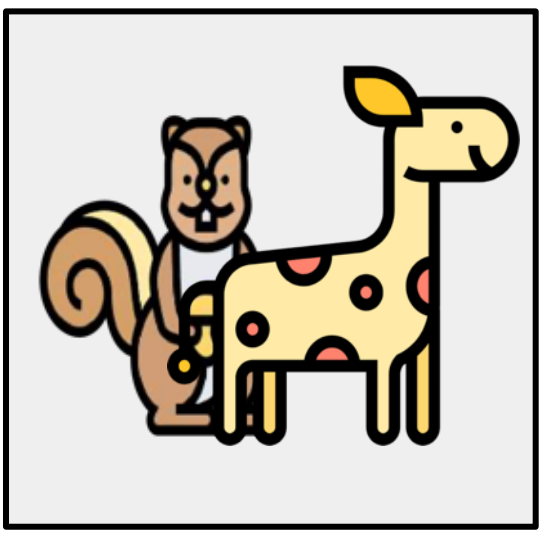

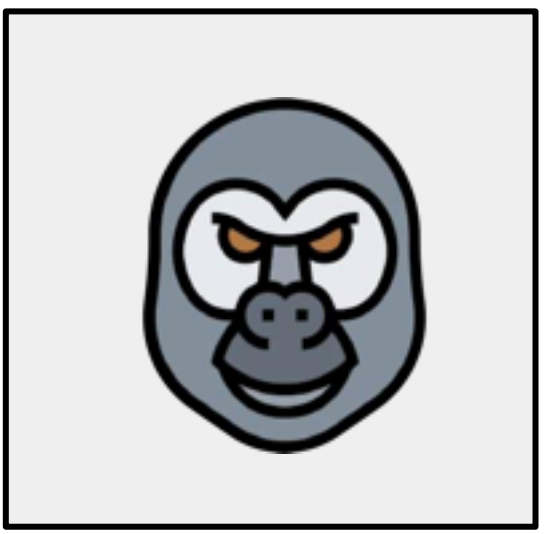

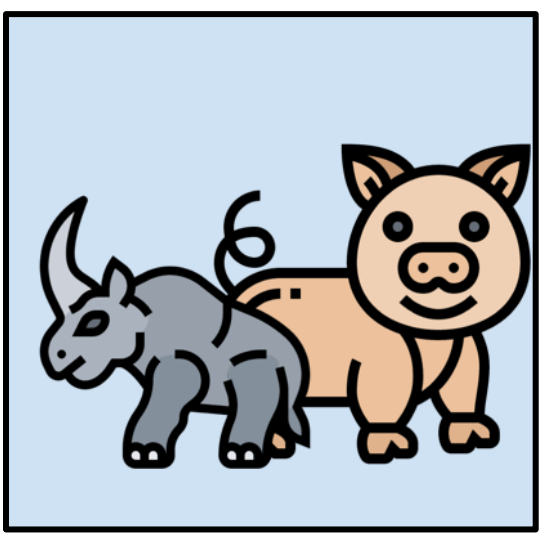

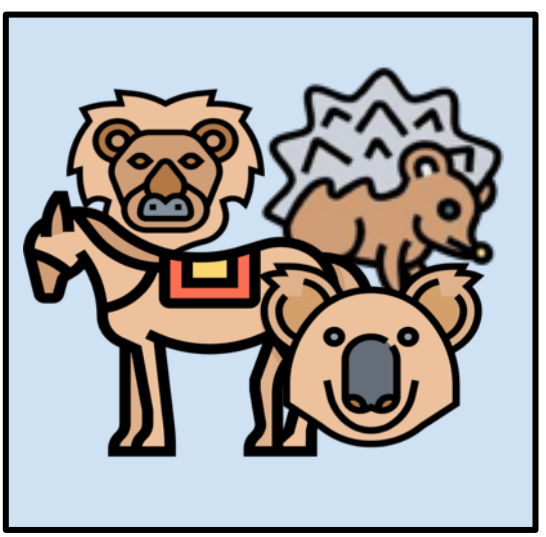

MATCHING ZOO ITEMS

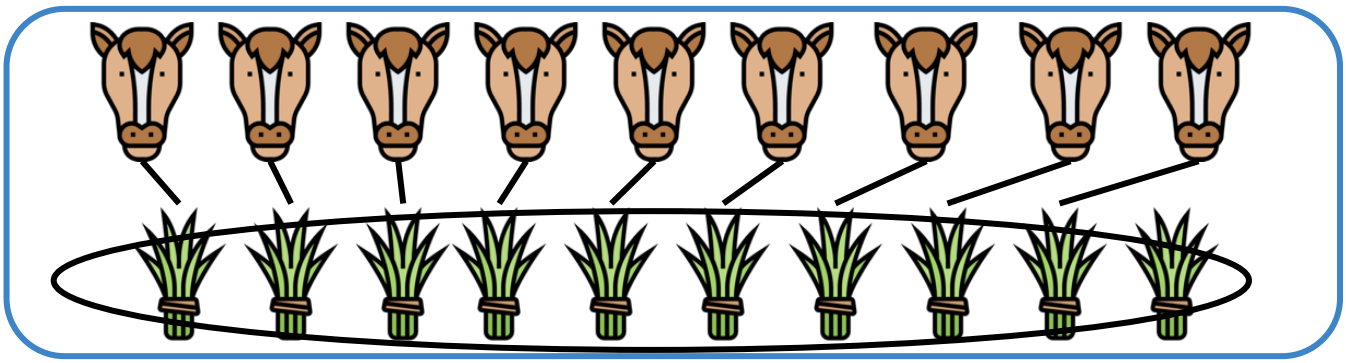

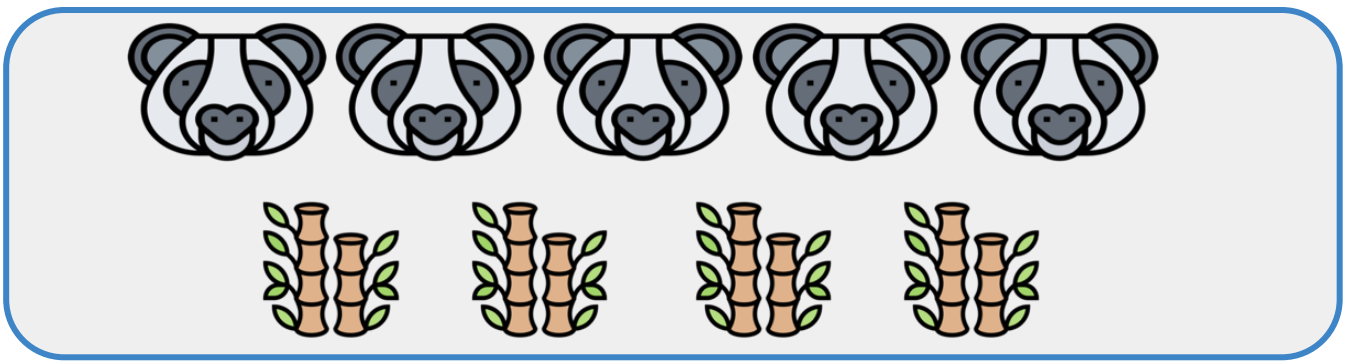

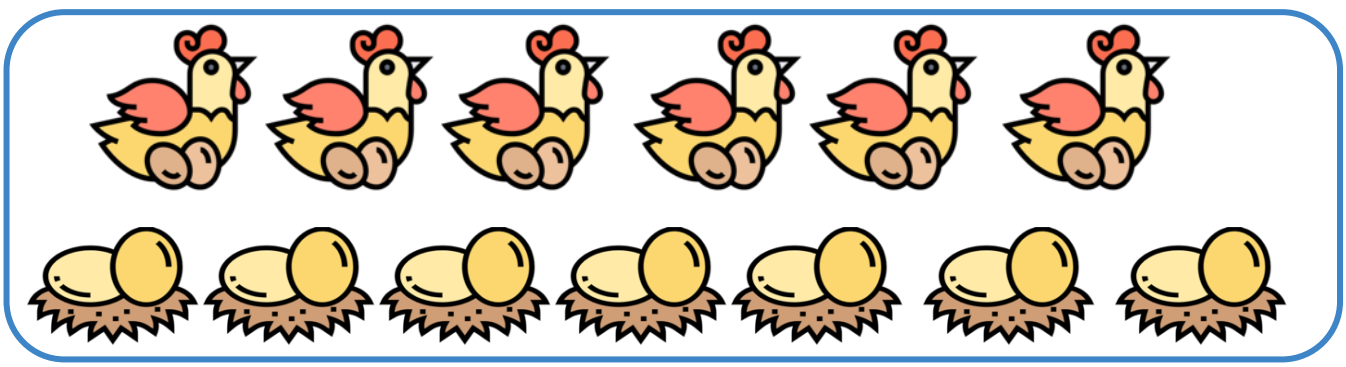

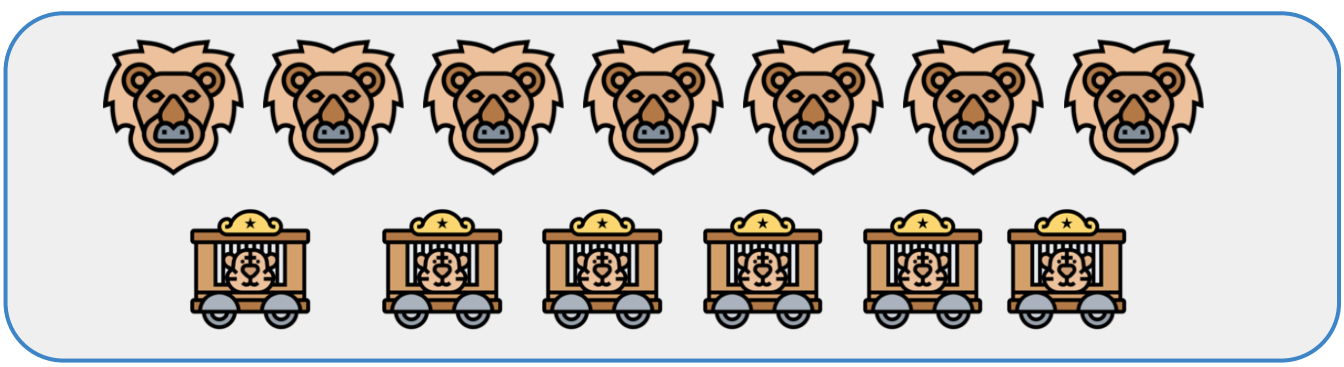

Draw lines to match the objects together. Circle the group that has more.

CHECK IT

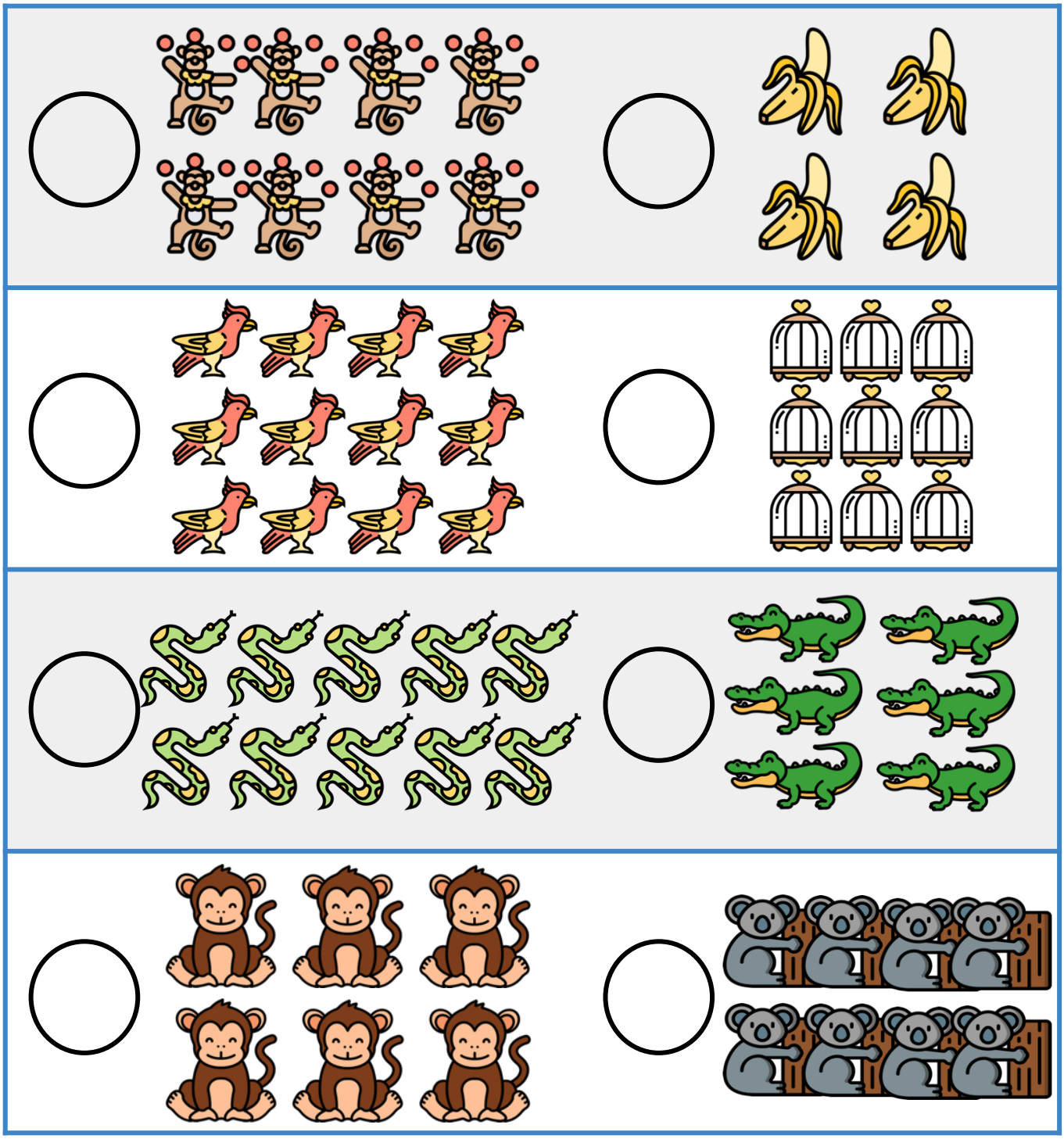

Put a ( ) on the circle that has more objects and (X) for less.

COUNT ON THEM

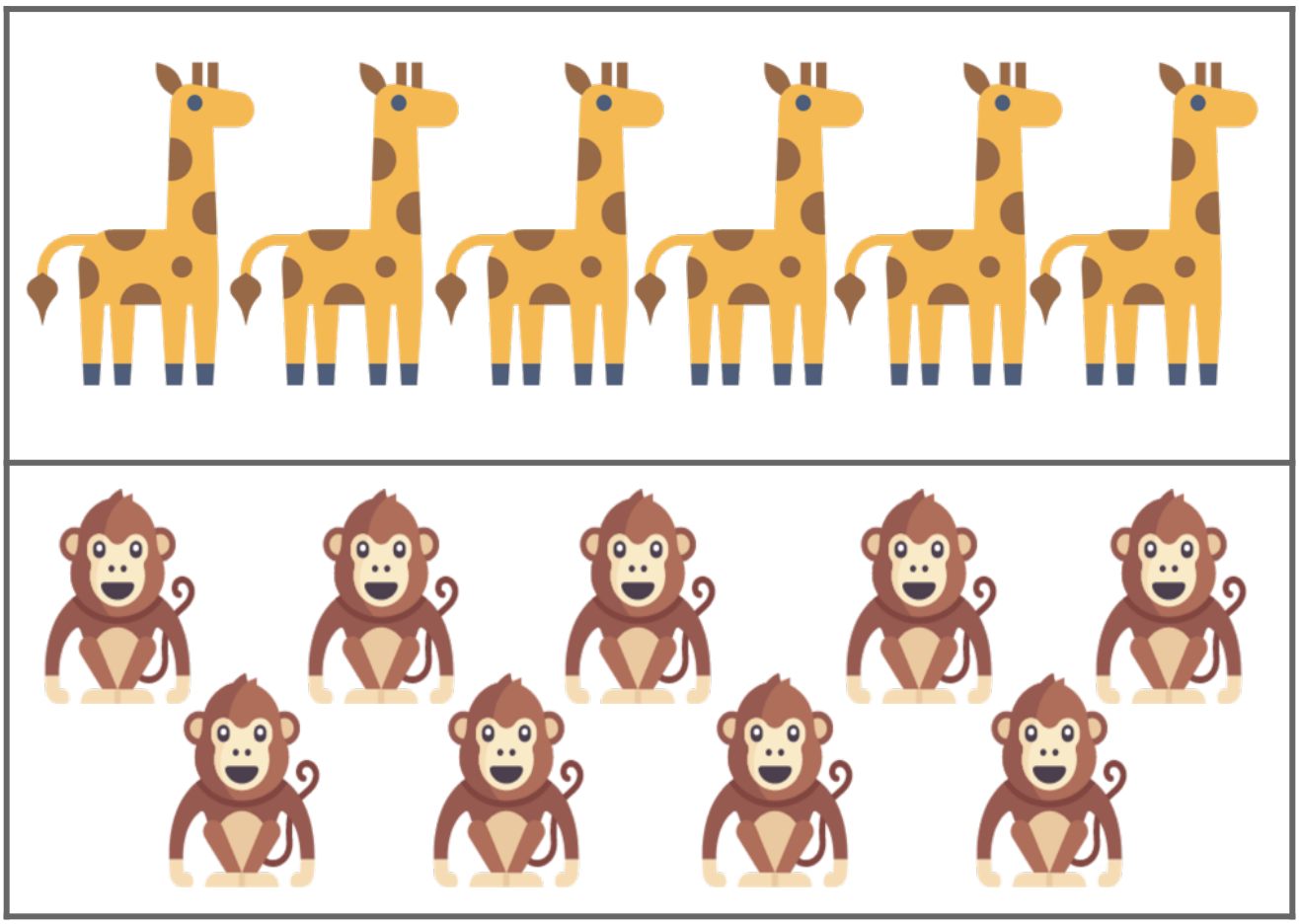

Answer the questions below.

1.How many monkeys are there? ____

2.How many giraffes are there ? _____

3.Which group has more number of animals? ____

4.Which group has lesser number of animals?_____

LESS IS MORE

Color the letter of the box that presents lesser number of animals.

A

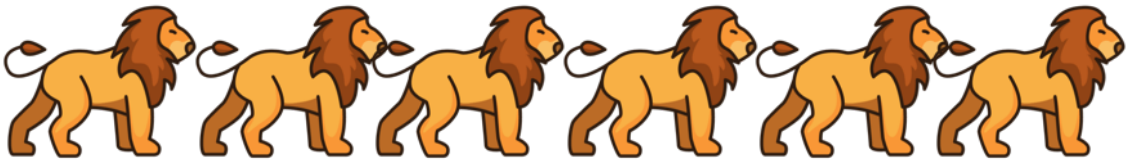

B

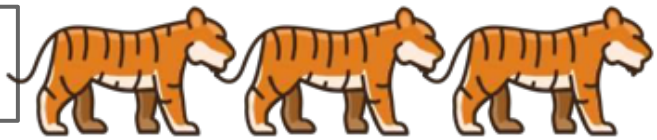

A

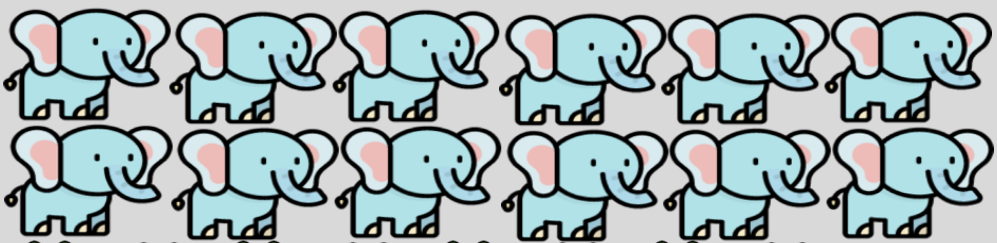

B

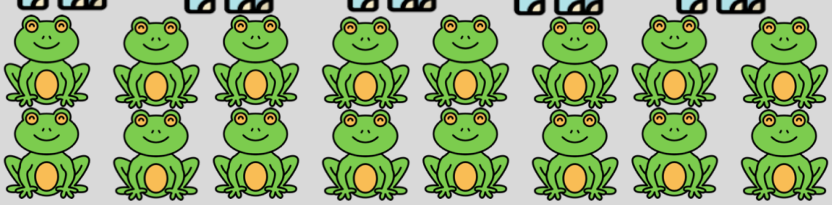

A

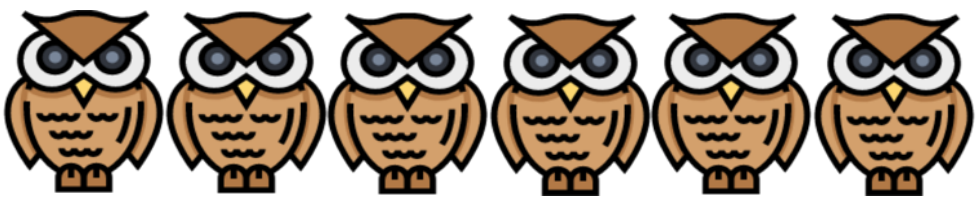

B

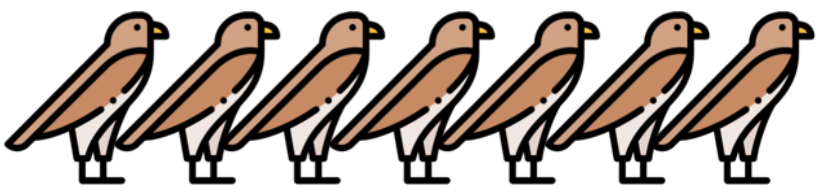

MORE OR LESS

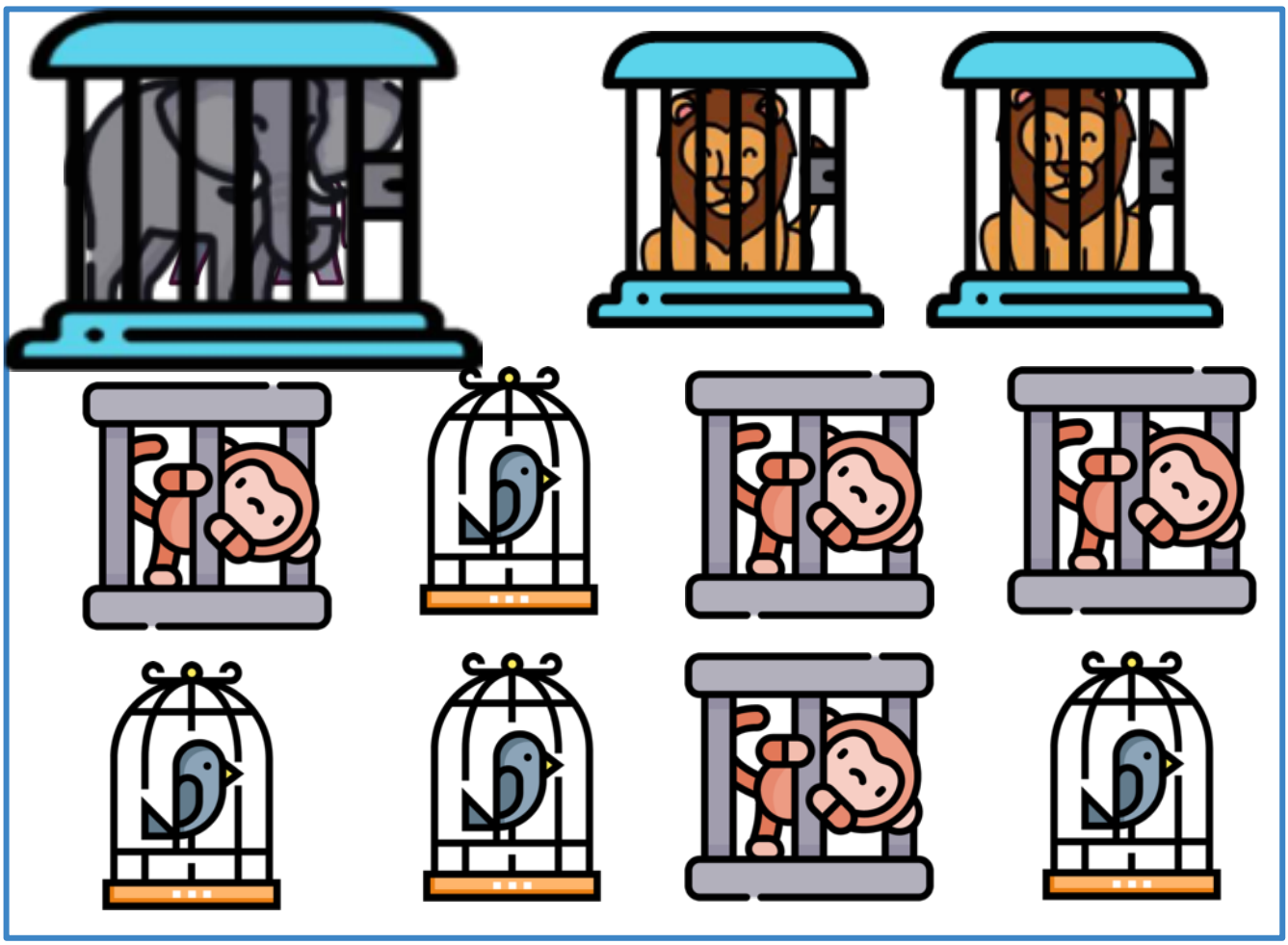

Write more or less to complete the sentences.

1. The number of elephant is _____ than the number of monkeys in the zoo.
2. The number of lions is _____ than the elephant.
3. The number of monkeys is _____ than the number of birds in the zoo.
4. The number of birds is _____ than lions.
5. The number of lions is _____ than the monkeys.

COLOR LESS

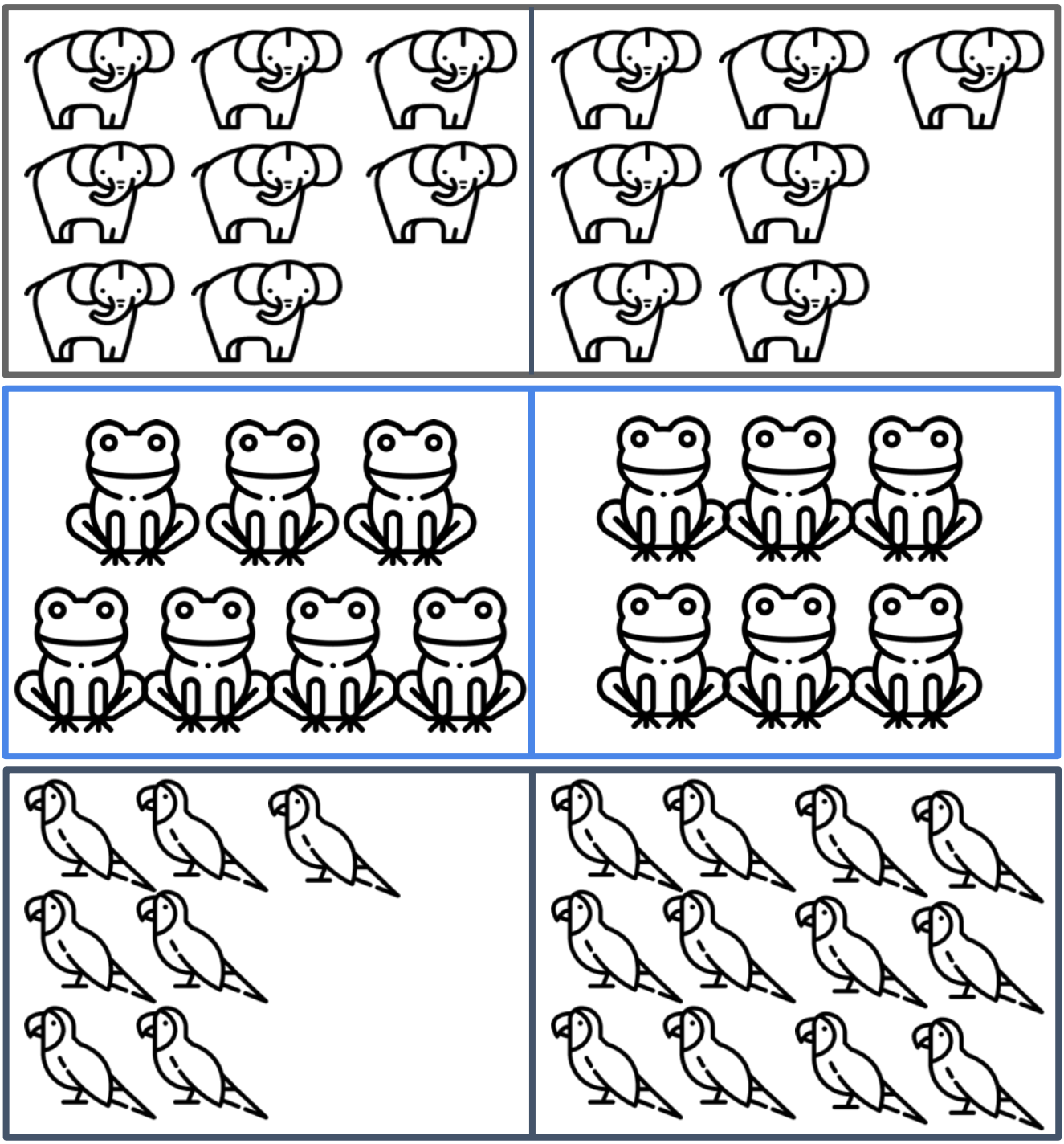

Color the animals that has lesser number.

WHICH IS WHICH

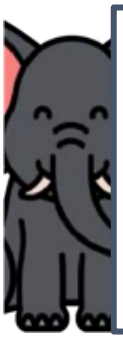

Encircle the correct answer.

1. There are 5 elephants and 8 giraffes. Which group of animal has bigger number?

Elephants Giraffes

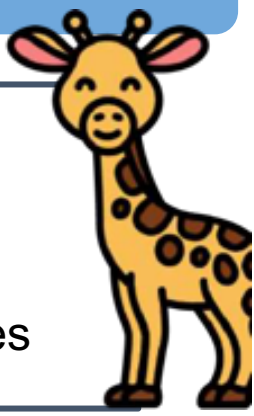

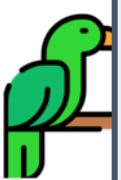

2. In a birds cage,there are 10 blue birds and 9 green birds.Which has lesser number?

Green Birds Blue Birds

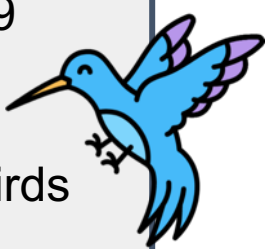

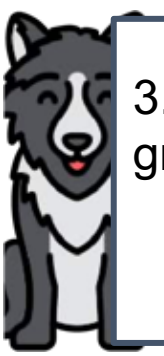

3. In a zoo, there are 5 tigers and 8 wolves. Which group of animals has the bigger number?

Wolf Tiger

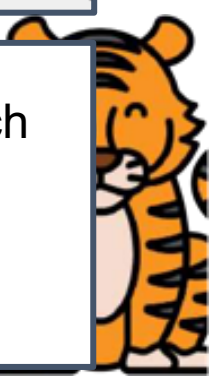

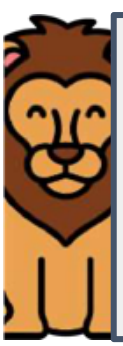

4. There are 12 lions and 23 zebras. Which of these two is lesser in terms of number?

Lion Zebra

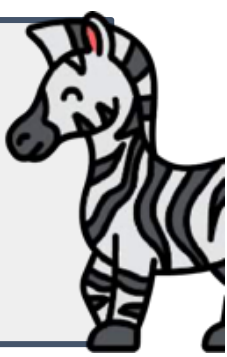

NUMBER OF YOUR CHOICE

Write a number to make each statement correct. Write your answer on the circle.

1. The number of tigers is 2 more than the lion.

23

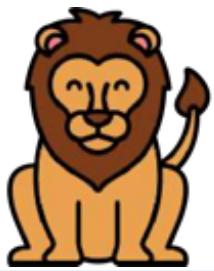

21

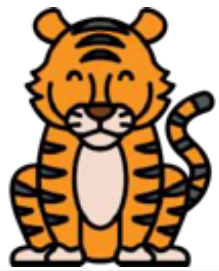

2.

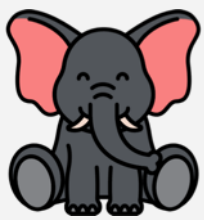

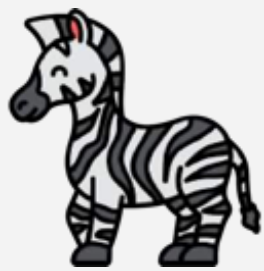

The number of elephants is less than those of zebras.

3.

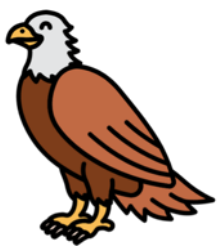

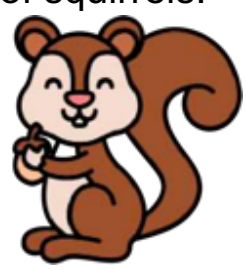

The number of eagles is 5 less than the number of squirrels.

4.

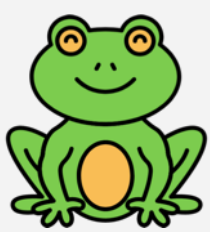

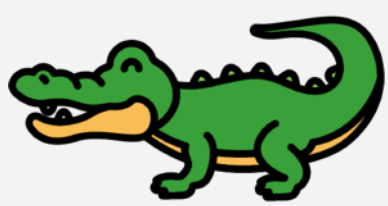

The number of frogs is 4 more than the number of crocodiles.

SPOT THE DIFFERENCE

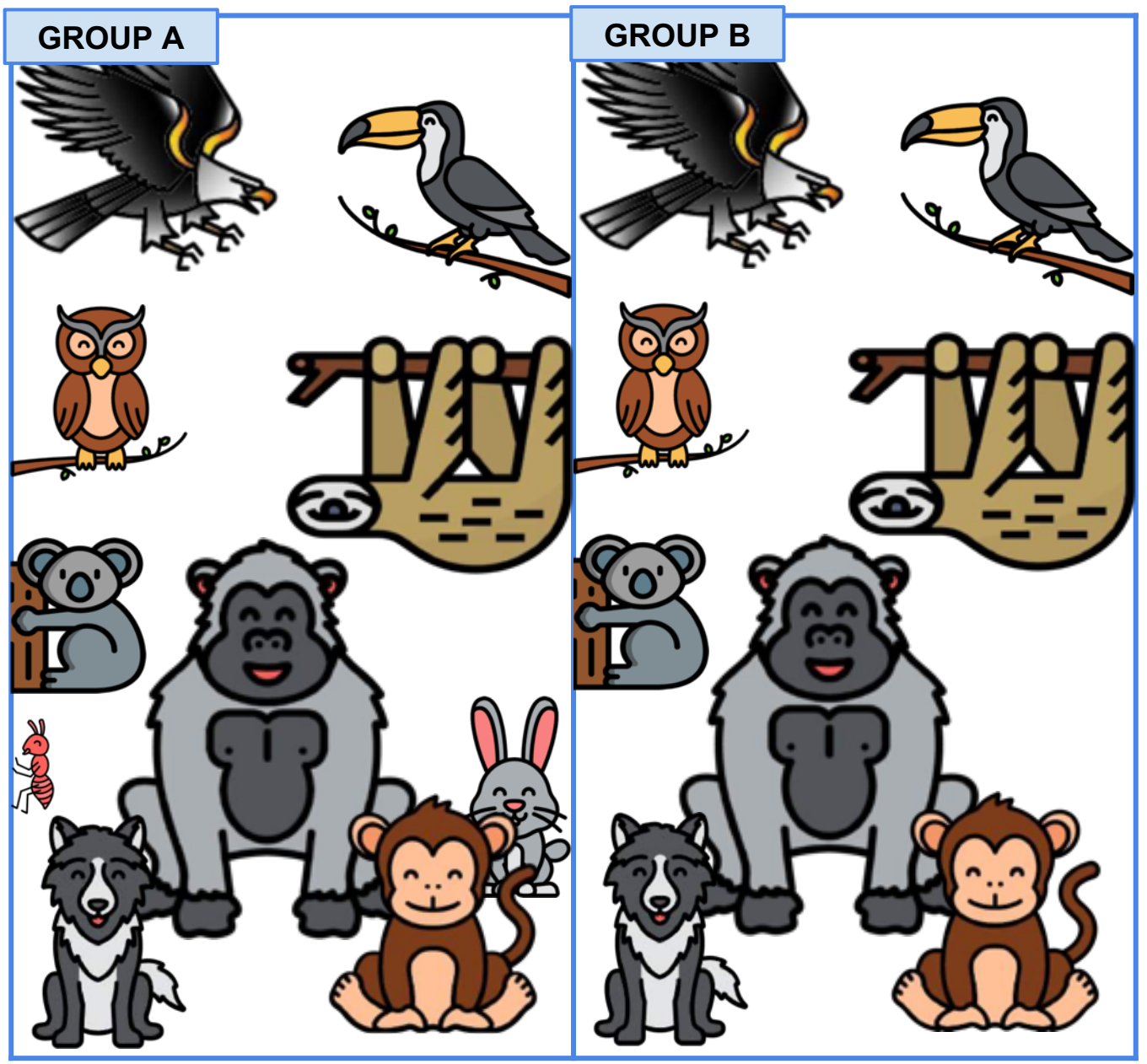

Complete the sentence below.

Group A has _____ number of animals than Group B.